# Hints and Solutions for A Gentle Introduction to the Art of Mathematics

Version 3.1

Joseph Fields

Southern Connecticut State University

Copyright © 2013 Joseph E. Fields. Permission is granted to copy, distribute and/or modify this document under the terms of the GNU Free Documentation License, Version 1.3 or any later version published by the Free Software Foundation; with no Invariant Sections, no Front-Cover Texts, and no Back-Cover Texts.

The latest version of this book is available (without charge) in portable document format at

`http://www.southernct.edu/~fields/`

There are currently 4 optional versions of this text. The different options are distinguished with flags following the version number. Thus you may see a plain "version 3.1" (no flags) or any of the following: "version 3.1S", "version 3.1N", or "version 3.1SN". The S flag is for those who prefer the symbol $\sim$ to represent logical negation. (The default is to use the symbol $\neg$ for logical negation.) The N flag distinguishes a version in which the convention that 1 is the smallest natural number is followed throughout. The absence of the N flag indicates the original version of the text in which the naturals do not contain 0 in chapters 1 through 4 and (after the Peano axioms are introduced) that convention is changed to the more modern rule.

# Chapter 1

# Introduction and notation

## 1.1 Basic sets

### Exercises — 1.1

1. Each of the quantities indexing the rows of the following table is in one or more of the sets which index the columns. Place a check mark in a table entry if the quantity is in the set.

| | $\mathbb{N}$ | $\mathbb{Z}$ | $\mathbb{Q}$ | $\mathbb{R}$ | $\mathbb{C}$ |
|---|---|---|---|---|---|
| $17$ | | | | | |
| $\pi$ | | | | | |
| $22/7$ | | | | | |
| $-6$ | | | | | |
| $e^0$ | | | | | |
| $1+i$ | | | | | |
| $\sqrt{3}$ | | | | | |
| $i^2$ | | | | | |

Note that these sets contain one another, so if you determine that a number is a natural number it is automatically an integer and a rational number and a real number and a complex number...

2. Write the set $\mathbb{Z}$ of integers using a singly infinite listing.

   What the heck is meant by a "singly infinite listing"? To help you figure this out, note that

$$\ldots -3, -2, -1, 0, 1, 2, 3, \ldots$$

   is a doubly infinite listing.

3. Identify each as rational or irrational.

   (a) $5021.2121212121\ldots$

   (b) $0.2340000000\ldots$

   (c) $12.31331133311133331111\ldots$

   (d) $\pi$

   (e) $2.98765432198765432198765432 1\ldots$

   rat,rat,irr,irr,rat

4. The "see and say" sequence is produced by first writing a 1, then iterating the following procedure: look at the previous entry and say how many entries there are of each integer and write down what you just said. The first several terms of the "see and say" sequence are $1, 11, 21, 1112, 3112, 211213, 312213, 212223, \ldots$. Comment on the rationality (or irrationality) of the number whose decimal digits are obtained by concatenating the "see and say" sequence.

$$0.11121111231122112 13...$$

Experiment!

What would it mean for this number to be rational? If we were to run into an element of the "see and say" sequence that is its own description, then from that point onward the sequence would get stuck repeating the same thing over and over (and the number whose digits are found by concatenating the elements of the "see and say" sequence will enter into a repeating pattern.)

5. Give a description of the set of rational numbers whose decimal expansions terminate. (Alternatively, you may think of their decimal expansions ending in an infinitely-long string of zeros.)

If a decimal expansion terminates after, say, k digits, can you figure out how to produce an integer from that number? Think about multiplying by something ...

6. Find the first 20 decimal places of $\pi$, $3/7$, $\sqrt{2}$, $2/5$, $16/17$, $\sqrt{3}$, $1/2$ and $42/100$. Classify each of these quantity's decimal expansion as: terminating, having a repeating pattern, or showing no discernible pattern.

   A calculator will generally be inadequate for this problem. You should try using a CAS (Computer Algebra System). I would recommend the Sage computer algebra system because like this book it is free – you can download sage and run it on your own system or you can try it out online without installing. Check it out at www.sagemath.org.

   You can get sage to output $\pi$ to high accuracy by typing `pi.N(digits=21)` at the sage> prompt.

7. Consider the process of long division. Does this algorithm give any insight as to why rational numbers have terminating or repeating decimal expansions? Explain.

   You really need to actually sit down and do some long division problems. When in the process do you suddenly realize that the digits are going to repeat? Must this decision point always occur? Why?

8. Give an argument as to why the product of two rational numbers is again a rational.

   Take for granted that the usual rule for multiplying two fractions is okay to use:

$$\frac{a}{b} * \frac{c}{d} = \frac{ac}{bd}.$$

   How do you know that the result is actually a rational number?

9. Perform the following computations with complex numbers

   (a) $(4 + 3i) - (3 + 2i)$

   (b) $(1 + i) + (1 - i)$

   (c) $(1 + i) \cdot (1 - i)$

   (d) $(2 - 3i) \cdot (3 - 2i)$

   These are straightforward. If you really must verify these somehow, you can go to a CAS like Sage, or you can learn how to enter complex numbers on your graphing calculator. (On my TI-84, you get i by hitting the 2nd key and then the decimal point.)

10. The *conjugate* of a complex number is denoted with a superscript star, and is formed by negating the imaginary part. Thus if $z = 3 + 4i$ then the conjugate of $z$ is $z^* = 3 - 4i$. Give an argument as to why the product of a complex number and its conjugate is a real quantity. (I.e. the imaginary part of $z \cdot z^*$ is necessarily 0, no matter what complex number is used for $z$.)

    This is really easy, but be sure to do it generically. In other words, don't just use examples – do the calculation with variables for the real and imaginary parts of the complex number.

## 1.2 Definitions: Prime numbers

### Exercises — 1.2

1. Find the prime factorizations of the following integers.

   (a) 105

   (b) 414

   (c) 168

   (d) 1612

   (e) 9177

   Divide out the obvious factors in order to reduce the complexity of the remaining problem. The first number is divisible by 5. The next three are all even. Recall that a number is divisible by 3 if and only if the sum of its digits is divisible by 3.

2. Use the sieve of Eratosthenes to find all prime numbers up to 100.

| | | | | | | | | | |
|---|---|---|---|---|---|---|---|---|---|
| 1 | 2 | 3 | 4 | 5 | 6 | 7 | 8 | 9 | 10 |
| 11 | 12 | 13 | 14 | 15 | 16 | 17 | 18 | 19 | 20 |
| 21 | 22 | 23 | 24 | 25 | 26 | 27 | 28 | 29 | 30 |
| 31 | 32 | 33 | 34 | 35 | 36 | 37 | 38 | 39 | 40 |
| 41 | 42 | 43 | 44 | 45 | 46 | 47 | 48 | 49 | 50 |
| 51 | 52 | 53 | 54 | 55 | 56 | 57 | 58 | 59 | 60 |
| 61 | 62 | 63 | 64 | 65 | 66 | 67 | 68 | 69 | 70 |
| 71 | 72 | 73 | 74 | 75 | 76 | 77 | 78 | 79 | 80 |
| 81 | 82 | 83 | 84 | 85 | 86 | 87 | 88 | 89 | 90 |
| 91 | 92 | 93 | 94 | 95 | 96 | 97 | 98 | 99 | 100 |

   The primes used in this instance of the sieve are just 2, 3, 5 and 7. Any number less than 100 that isn't a multiple of 2, 3, 5 or 7 will not be crossed off during the sieving process. If you're still unclear about the process, try a web search for `"Sieve of Eratosthenes" +applet`,

there are several interactive applets that will help you to understand how to sieve.

3. What would be the largest prime one would sieve with in order to find all primes up to 400?

   Remember that if a number factors into two multiplicands, the smaller of them will be less than the square root of the original number.

4. Characterize the prime factorizations of numbers that are perfect squares.

   It might be helpful to write down a bunch of examples. Think about how the prime factorization of a number gets transformed when we square it.

5. Complete the following table which is related to the conjecture that whenever $p$ is a prime number, $2^p - 1$ is also a prime.

| $p$ | $2^p - 1$ | prime? | factors |
|---|---|---|---|
| 2 | 3 | yes | 1 and 3 |
| 3 | 7 | yes | 1 and 7 |
| 5 | 31 | yes | |
| 7 | 127 | | |
| 11 | | | |

   You'll need to determine if $2^{11} - 1 = 2047$ is prime or not. If you never figured out how to read the table of primes on page 15, here's a hint: If 2047 was a prime there would be a 7 in the cell at row 20, column 4.

   A quick way to find the factors of a not-too-large number is to use the "table" feature of your graphing calculator. If you enter y1=2047/X and select the table view (2ND GRAPH). Now, just scan down the entries until you find one with nothing after the decimal point. That's an X that evenly divides 2047!

   An even quicker way is to type `factor(2047)` in Sage.

6. Find a counterexample for the conjecture that $x^2 - 31x + 257$ evaluates to a prime number whenever $x$ is a natural number.

   Part of what makes the "prime-producing-power" of that polynomial impressive is that it gives each prime twice – once on the descending arm of the parabola and once on the ascending arm. In other words, the polynomial gives prime values on a set of contiguous natural numbers 0,1,2, ..., N and the vertex of the parabola that is its graph lies dead in the middle of that range. You can figure out what N is by thinking about the other end of the range: (-1)2 + 31 (-1) + 257 = 289 (289 is not a prime, you should recognize it as a perfect square.)

7. Use the second definition of "prime" to see that 6 is not a prime. In other words, find two numbers (the $a$ and $b$ that appear in the definition) such that 6 is not a factor of either, but *is* a factor of their product.

   Well, we know that 6 really isn't a prime... Maybe its factors enter into this somehow...

8. Use the second definition of "prime" to show that 35 is not a prime.

   How about $a = 2 \cdot 5$ and $b = 3 \cdot 7$. Now you come up with a different pair!

9. A famous conjecture that is thought to be true (but for which no proof is known) is the Twin Prime conjecture. A pair of primes is said to be twin if they differ by 2. For example, 11 and 13 are twin primes, as are 431 and 433. The Twin Prime conjecture states that there are an infinite number of such twins. Try to come up with an argument as to why 3, 5 and 7 are the only prime triplets.

   It has to do with one of the numbers being divisible by 3. (Why is this forced to be the case?) If that number isn't actually 3, then you know it's composite.

10. Another famous conjecture, also thought to be true – but as yet unproved, is Goldbach's conjecture. Goldbach's conjecture states that every even number greater than 4 is the sum of two odd primes. There is a function $g(n)$, known as the Goldbach function, defined on the positive integers, that gives the number of different ways to write a given number as the sum of two odd primes. For example $g(10) = 2$ since $10 = 5 + 5 = 7 + 3$. Thus another version of Goldbach's conjecture is that $g(n)$ is positive whenever $n$ is an even number greater than 4.

    Graph $g(n)$ for $6 \leq n \leq 20$.

    If you don't like making graphs, a table of the values of g(n) would suffice. Note that we don't count sums twice that only differ by order. For example, 16 = 13+3 and 11+5 (and 5+11 and 3+13) but g(16)=2.

## 1.3 More scary notation

### Exercises — 1.3

1. How many quantifiers (and what sorts) are in the following sentence?

   "Everybody has *some* friend that thinks they know everything about a sport."

   Four.

2. The sentence "Every metallic element is a solid at room temperature." is false. Why?

   The chemical symbol for an element that is an exception is Hg which stands for "Hydro-argyrum" it is also known as "liquid silver" or "quick silver".

3. The sentence "For every pair of (distinct) real numbers there is another real number between them." is true. Why?

   Think about this: is there any way to (using a formula) find a number that lies in between two other numbers?

4. Write your own sentences containing four quantifiers. One sentence in which the quantifiers appear ($\forall\exists\forall\exists$) and another in which they appear ($\exists\forall\exists\forall$).

   You're on your own here. Be inventive!

## 1.4 Definitions of elementary number theory

### Exercises — 1.4

1. An integer $n$ is *doubly-even* if it is even, and the integer $m$ guaranteed to exist because $n$ is even is itself even. Is 0 doubly-even? What are the first 3 positive, doubly-even integers?

   Answers: yes, 0,4 and 8.

2. Dividing an integer by two has an interesting interpretation when using binary notation: simply shift the digits to the right. Thus, $22 = 10110_2$ when divided by two gives $1011_2$ which is $8 + 2 + 1 = 11$. How can you recognize a doubly-even integer from its binary representation?

   Even numbers have a zero in their units place. What digit must also be zero in a doubly-even number's binary representation?

3. The *octal* representation of an integer uses powers of 8 in place notation. The digits of an octal number run from 0 to 7, one never sees 8's or 9's. How would you represent 8 and 9 as octal numbers? What octal number comes immediately after $777_8$? What (decimal) number is $777_8$?

   Eight is $10_8$, nine is $11_8$. The point of asking questions about 777, is that (in octal) 7 is the digit that is analogous to 9 in base-10. Thus $777_8$ is something like $999_{10}$ in that the number following both of them is written 1000 (although $1000_8$ and $1000_{10}$ are certainly not equal!)

4. One method of converting from decimal to some other base is called *repeated division*. One divides the number by the base and records the remainder – one then divides the quotient obtained by the base and records the remainder. Continue dividing the successive quotients by the base until the quotient is smaller than the base. Convert 3267 to base-7 using repeated division. Check your answer by using the meaning of base-7 place notation. (For example $54321_7$ means $5 \cdot 7^4 + 4 \cdot 7^3 + 3 \cdot 7^2 + 2 \cdot 7^1 + 1 \cdot 7^0$.)

   It is helpful to write something of the form $n = qd + r$ at each stage. The first two stages should look like

$$3267 = 466 \cdot 7 + 5$$

$$466 = 66 \cdot 7 + 4$$

   you do the rest...

5. State a theorem about the octal representation of even numbers.

   One possibility is to mimic the result for base-10 that an even number always ends in 0,2,4,6 or 8.

6. In hexadecimal (base-16) notation one needs 16 "digits," the ordinary digits are used for 0 through 9, and the letters A through F are used to give single symbols for 10 through 15. The first 32 natural number in hexadecimal are: 1,2,3,4,5,6,7,8,9,A,B,C,D,E,F,10,11,12,13,14,15,16, 17,18,19,1A, 1B,1C,1D,1E,1F,20.

   Write the next 10 hexadecimal numbers after $AB$.

   Write the next 10 hexadecimal numbers after $FA$.

   As a check, the tenth number after AB is B5.
   The tenth hexadecimal number after FA is 104.

7. For conversion between the three bases used most often in Computer Science we can take binary as the "standard" base and convert using a table look-up. Each octal digit will correspond to a binary triple, and each hexadecimal digit will correspond to a 4-tuple of binary numbers. Complete the following tables. (As a check, the 4-tuple next to $A$ in the table for hexadecimal should be 1010 – which is nice since $A$ is really 10 so if you read that as "ten-ten" it is a good aid to memory.)

| octal | binary |
|---|---|
| 0 | 000 |
| 1 | 001 |
| 2 | |
| 3 | |
| 4 | |
| 5 | |
| 6 | |
| 7 | |

| hexadecimal | binary |
|---|---|
| 0 | 0000 |
| 1 | 0001 |
| 2 | 0010 |
| 3 | |
| 4 | |
| 5 | |
| 6 | |
| 7 | |
| 8 | |
| 9 | |
| A | |
| B | |
| C | |
| D | |
| E | |
| F | |

This is just counting in binary. Remember the sanity check that the hexadecimal digit A is represented by 1010 in binary. ($10_{10} = A_{16} = 1010_2$)

8. Use the tables from the previous problem to make the following conversions.

   (a) Convert $757_8$ to binary.

   (b) Convert $1007_8$ to hexadecimal.

   (c) Convert $100101010110_2$ to octal.

   (d) Convert 1111101000110101 to hexadecimal.

   (e) Convert $FEED_{16}$ to binary.

   (f) Convert $FFFFFF_{16}$ to octal.

   Answers for the first three:

$$757_8 = 111101111_2$$

$$1007_8 = 001000000111_2 = 001000000111_2 = 207_{16}$$

$$100101010110_2 = 4526_8$$

9. It is a well known fact that if a number is divisible by 3, then 3 divides the sum of the (decimal) digits of that number. Is this result true in base 7? Do you think this result is true in *any* base?

   Might this effect have something to do with 10 being just one bigger than 9 (a multiple of 3)?

10. Suppose that 340 pounds of sand must be placed into bags having a 50 pound capacity. Write an expression using either floor or ceiling notation for the number of bags required.

    Seven 50 pound bags would hold 350 pounds of sand. They'd also be able to handle 340 pounds!

11. True or false?

$$\left\lfloor \frac{n}{d} \right\rfloor < \left\lceil \frac{n}{d} \right\rceil$$

for all integers $n$ and $d > 0$. Support your claim.

You have to try a bunch of examples. You should try to make sure the examples you try cover all the possibilities. The pairs that provide counterexamples (i.e. show the statement is false in general) are relatively sparse, so be systematic.

12. What is the value of $\lceil \pi \rceil^2 - \lceil \pi^2 \rceil$?

$\pi^2 = 9.8696$

13. Assuming the symbols $n$,$d$,$q$ and $r$ have meanings as in the quotient-remainder theorem (see page 29 of GIAM). Write expressions for $q$ and $r$, in terms of $n$ and $d$ using floor and/or ceiling notation.

I just can't bring myself to spoil this one for you, you really need to work this out on your own.

14. Calculate the following quantities:

(a) 3 mod 5

(b) 37 mod 7

(c) 1000001 mod 100000

(d) 6 div 6

(e) 7 div 6

(f) 1000001 div 2

The even numbered ones are 2, 1, 500000.

15. Calculate the following binomial coefficients:

    (a) $\binom{3}{0}$

    (b) $\binom{7}{7}$

    (c) $\binom{13}{5}$

    (d) $\binom{13}{8}$

    (e) $\binom{52}{7}$

    The even numbered ones are 1 and 1287. The TI-84 calculates binomial coefficients. The symbol used is nCr (which is placed between the numbers – i.e. it is an infix operator). You get nCr as the 3rd item in the PRB menu under MATH. In sage the command is `binomial(n,k)`.

16. An ice cream shop sells the following flavors: chocolate, vanilla, strawberry, coffee, butter pecan, mint chocolate chip and raspberry. How many different bowls of ice cream – with three scoops – can they make?

    You're choosing three things out of a set of size seven...

## 1.5 Some algorithms of elementary number theory

### Exercises — 1.5

1. Trace through the division algorithm with inputs $n = 27$ and $d = 5$, each time an assignment statement is encountered write it out. How many assignments are involved in this particular computation? r=27
q=0
r=27-5=22
q=0+1=1
r=22-5=17
q=1+1=2
r=17-5=12
q=2+1=3
r=12-5=7
q=3+1=4
r=7-5=2
q=4+1=5
return r is 2 and q is 5.

2. Find the gcd's and lcm's of the following pairs of numbers.

| $a$ | $b$ | $\gcd(a,b)$ | $\mathrm{lcm}(a,b)$ |
|---|---|---|---|
| 110 | 273 | | |
| 105 | 42 | | |
| 168 | 189 | | |

For such small numbers you can just find their prime factorizations and use that, although it might be useful to practice your understanding of the Euclidean algorithm by tracing through it to find the gcd's and

then using the formula

$$\mathrm{lcm}((,a),b) = \frac{ab}{\gcd((,a),b).}$$

3. Formulate a description of the gcd of two numbers in terms of their prime factorizations in the general case (when the factorizations may include powers of the primes involved).

   Suppose that one number's prime factorization contains $p^e$ and the other contains $p^f$, where $e < f$. What power of $p$ will divide both, $p^e$ or $p^f$ ?

4. Trace through the Euclidean algorithm with inputs $a = 3731$ and $b = 2730$, each time the assignment statement that calls the division algorithm is encountered write out the expression $a = qb + r$. (With the actual values involved !)

   The quotients you obtain should alternate between 1 and 2.

## 1.6 Rational and irrational numbers

### Exercises — 1.6

1. Rational Approximation is a field of mathematics that has received much study. The main idea is to find rational numbers that are very good approximations to given irrationals. For example, 22/7 is a well-known rational approximation to $\pi$. Find good rational approximations to $\sqrt{2}, \sqrt{3}, \sqrt{5}$ and $e$.

   One approach is to truncate a decimal approximation and then rationalize. E.g. $\sqrt{2}$ is approximately 1.4142, so 14142/10000 isn't a bad approximator (although naturally 7071/5000 is better since it involves smaller numbers).

2. The theory of base-$n$ notation that we looked at in the sub-section on base-$n$ can be extended to deal with real and rational numbers by introducing a decimal point (which should probably be re-named in accordance with the base) and adding digits to the right of it. For instance 1.1011 is binary notation for $1\cdot 2^0+1\cdot 2^{-1}+0\cdot 2^{-2}+1\cdot 2^{-3}+1\cdot 2^{-4}$ or $1+\frac{1}{2}+\frac{1}{8}+\frac{1}{16}=1\frac{11}{16}$.
   Consider the binary number .101001000100001000001000000 1 . . ., is this number rational or irrational? Why?

   Does the rule about rational numbers having terminating or repeating decimal representations carry over to other bases?

3. If a number $x$ is even, it's easy to show that its square $x^2$ is even. The lemma that went unproved in this section asks us to start with a square ($x^2$) that is even and deduce that the unsquared number ($x$) is even. Perform some numerical experimentation to check whether this assertion is reasonable. Can you give an argument that would prove it?

   What if the lemma wasn't true? Can you work out what it would mean if we had a number x such that x2 was even but x itself was odd?

4. The proof that $\sqrt{2}$ is irrational can be generalized to show that $\sqrt{p}$ is irrational for every prime number $p$. What statement would be equivalent to the lemma about the parity of $x$ and $x^2$ in such a generalization?

   Hint: Saying "x is even" is the same thing as saying "x is evenly divisible by 2." Replace the 2 by $p$ and you're halfway there...

5. Write a proof that $\sqrt{3}$ is irrational.

   You can mostly just copy the argument for $\sqrt{2}$.

## 1.7 Relations

### Exercises — 1.7

1. Consider the numbers from 1 to 10. Give the set of pairs of these numbers that corresponds to the divisibility relation.

   A pair is "in" the relation when the first number gazinta the second number. 1 gazinta anything, 2 gazinta the even numbers, 3 gazinta 3, 6 and 9, etc. (Also a number always gazinta itself.)

2. The *domain* of a function (or binary relation) is the set of numbers appearing in the first coordinate. The *range* of a function (or binary relation) is the set of numbers appearing in the second coordinate.

   Consider the set $\{0, 1, 2, 3, 4, 5, 6\}$ and the function $f(x) = x^2 \pmod 7$. Express this function as a relation by explicitly writing out the set of ordered pairs it contains. What is the range of this function?

$$f = \{(0,0), (1,1), (2,4), (3,2), (4,2), (5,4), (6,1)\}$$

$$\mathrm{Rng}(f) = \{0, 1, 2, 4\}$$

3. What relation on the numbers from 1 to 10 does the following set of ordered pairs represent?

$$\{(1,1),(1,2),(1,3),(1,4),(1,5),(1,6),(1,7),(1,8),(1,9),(1,10),$$
$$(2,2),(2,3),(2,4),(2,5),(2,6),(2,7),(2,8),(2,9),(2,10),$$
$$(3,3),(3,4),(3,5),(3,6),(3,7),(3,8),(3,9),(3,10),$$
$$(4,4),(4,5),(4,6),(4,7),(4,8),(4,9),(4,10),$$
$$(5,5),(5,6),(5,7),(5,8),(5,9),(5,10),$$
$$(6,6),(6,7),(6,8),(6,9),(6,10),$$
$$(7,7),(7,8),(7,9),(7,10),$$
$$(8,8),(8,9),(8,10),$$
$$(9,9),(9,10),$$
$$(10,10)\}$$

Less-than-or-equal-to

4.

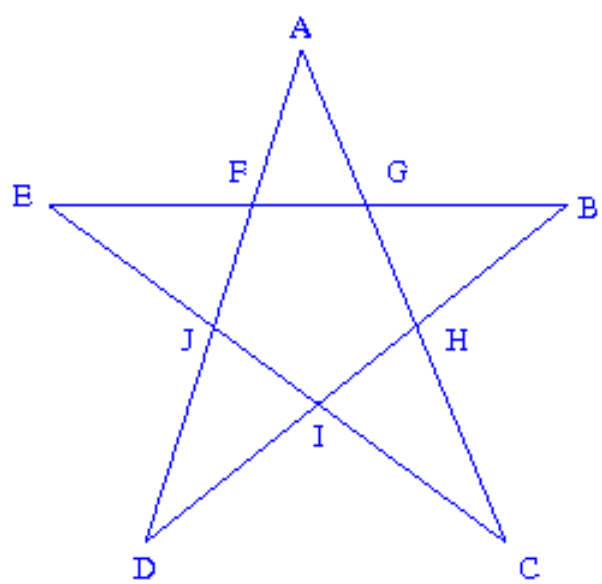

Draw a five-pointed star, label all 10 points. There are 40 triples of these labels that satisfy the betweenness relation. List them.

Yeah, hmmm. Forty is kind of a lot... Let's look at the points (E,F,G and B) on the horizontal line in the diagram below. The triples involving these four points are: (E,F,G), (G,F,E), (E,F,B), (B,F,E), (E,G,B), (B,G,E), (F,G,B), (B,G,F).

5. Sketch a graph of the relation

$$\{(x, y) \mid x, y \in \mathbb{R} \text{ and } y > x^2\}.$$

Is this the region above or below the curve $y = x^2$?

6. A function $f(x)$ is said to be *invertible* if there is another function $g(x)$ such that $g(f(x)) = x$ for all values of $x$. (Usually, the inverse function, $g(x)$ would be denoted $f^{-1}(x)$.) Suppose a function is presented to you as a relation – that is, you are just given a set of pairs. How can you distinguish whether the function represented by this list of input/output pairs is invertible? How can you produce the inverse (as a set of ordered pairs)?

   If $f$ sends $x$ to $y$, then we want $f^{-1}$ to send $y$ back to $x$. So the inverse just has the pairs in $f$ reversed. When is the inverse going to fail to be a function?

7. There is a relation known as "has color" which goes from the set

$$F = \{orange, cherry, pumpkin, banana\}$$

   to the set

$$C = \{orange, red, green, yellow\}.$$

   What pairs are in "has color"?

   Depending on your personal experience level with fruit there may be different answers. Certainly (orange, orange) will be one of the pairs, but (orange, green) happens too!

# Chapter 2

# Logic and quantifiers

## 2.1 Predicates and Logical Connectives

### Exercises — 2.1

1. Design a digital logic circuit (using and, or & not gates) that implements an exclusive or.

   First, it's essential to know what is meant by the term "exclusive or". This is the interpretation that many people give to the word "or" – where "X or Y" means either X is true or Y is true, but that it isn't the case that both X and Y are true. This (wrong) understanding of what "or" means is common because it is often the case that X and Y represent complimentary possibilities: old or new, cold or hot, right or wrong... The truth table for exclusive or (often written xor, pronounced "ex-or", symbolically it is usually $\oplus$) is

| $X$ | $Y$ | $X \oplus Y$ |
|---|---|---|
| $T$ | $T$ | $\phi$ |
| $T$ | $\phi$ | $T$ |
| $\phi$ | $T$ | $T$ |
| $\phi$ | $\phi$ | $\phi$ |

So it's true when one, or the other, but not both of its inputs are true. The upshot of the last sentence is that we can write $X \oplus Y \equiv (X \vee Y) \wedge \neg(X \wedge Y)$.

The above reformulation should help...

2. Consider the sentence "This is a sentence which does not refer to itself." which was given in the beginning of this chapter as an example. Is this sentence a statement? If so, what is its truth value?

   The only question in your mind, when deciding whether a sentence is a statement, should be "Does this thing have a definite truth value?" Well?

   Isn't it just plainly false?

3. Consider the sentence "This sentence is false." Is this sentence a statement?

   Try to justify why this sentence can't be either true or false.

4. Complete truth tables for each of the sentences $(A \wedge B) \vee C$ and $A \wedge (B \vee C)$. Does it seem that these sentences have the same logical content?

A tiny hint here: since the sentences involve 3 variables you'll need truth tables with 8 rows. Here's a template.

| $A$ | $B$ | $C$ | $(A \wedge B) \vee C$ | $A \wedge (B \vee C)$ |
|---|---|---|---|---|
| $T$ | $T$ | $T$ | | |
| $T$ | $T$ | $\phi$ | | |
| $T$ | $\phi$ | $T$ | | |
| $T$ | $\phi$ | $\phi$ | | |
| $\phi$ | $T$ | $T$ | | |
| $\phi$ | $T$ | $\phi$ | | |
| $\phi$ | $\phi$ | $T$ | | |
| $\phi$ | $\phi$ | $\phi$ | | |

5. There are two other logical connectives that are used somewhat less commonly than $\vee$ and $\wedge$. These are the Scheffer stroke and the Peirce arrow – written $|$ and $\downarrow$, respectively — they are also known as NAND and NOR.

   The truth tables for these connectives are:

| $A$ | $B$ | $A \mid B$ |
|---|---|---|
| $T$ | $T$ | $\phi$ |
| $T$ | $\phi$ | $T$ |
| $\phi$ | $T$ | $T$ |
| $\phi$ | $\phi$ | $T$ |

and

| $A$ | $B$ | $A \downarrow B$ |
|---|---|---|
| $T$ | $T$ | $\phi$ |
| $T$ | $\phi$ | $\phi$ |
| $\phi$ | $T$ | $\phi$ |
| $\phi$ | $\phi$ | $T$ |

   Find an expression for $(A \wedge \neg B) \vee C$ using only these new connectives (as well as negation and the variable symbols themselves).

   Sorry, I know this is probably the hardest problem in the chapter, but I'm (mostly) not going to help... Just one hint to help you get started: NAND and NOR are the negations of AND and OR (respectively) so, for example, $(X \wedge Y) \equiv \neg(A \mid B)$.

6. The famous logician Raymond Smullyan devised a family of logical puzzles around a fictitious place he called "the Island of Knights and Knaves." The inhabitants of the island are either knaves, who always make false statements, or knights, who always make truthful statements.

   In the most famous knight/knave puzzle, you are in a room which has only two exits. One leads to certain death and the other to freedom. There are two individuals in the room, and you know that one of them is a knight and the other is a knave, but you don't know which. Your challenge is to determine the door which leads to freedom by asking a single question.

   Ask one of them what the other one would say to do.

## 2.2 Implication

### Exercises — 2.2

1. The transitive property of equality says that if $a = b$ and $b = c$ then $a = c$. Does the implication arrow satisfy a transitive property? If so, state it.

   I sometimes like to rephrase the implication $X \implies Y$ as "X's truth forces Y to be true." Does that help? If we know that X being true forces Y to be true, and we also know that Y being true will force Z to be true, what can we conclude?

2. Complete truth tables for the compound sentences $A \implies B$ and $\neg A \vee B$.

   You should definitely be able to do this one on your own, but anyway, here's an outline of the table:

| $A$ | $B$ | $A \implies B$ | $\neg A \vee B$ |
|---|---|---|---|
| $T$ | $T$ | | |
| $T$ | $\phi$ | | |
| $\phi$ | $T$ | | |
| $\phi$ | $\phi$ | | |

3. Complete a truth table for the compound sentence $A \implies (B \implies C)$ and for the sentence $(A \implies B) \implies C$. What can you conclude about conditionals and the associative property?

   No help on this one other than to say that the associative property **does not** hold for implications.

4. Determine a sentence using the *and* connector ($\wedge$) that gives the negation of $A \implies B$.

   Hmmm... This will seem like a strange hint, but if you were to hear a kid at the playground say "Oh yeah? Well, I did call your mom a fatty and you still haven't clobbered me! Owww! OWWW!!! Stop hitting me!!"

   What conditional sentence was he attempting to negate?

5. Rewrite the sentence "Fix the toilet or I won't pay the rent!" as a conditional.

   The way I see it there are eight possible ways to arrange "You fix the toilet" and "I'll pay the rent" (or their respective negations) around an implication arrow. Here they all are. You decide which one sounds best.

   If you fix the toilet, then I'll pay the rent.
   If you fix the toilet, then I won't pay the rent.
   If you don't fix the toilet, I'll pay the rent.
   If you don't fix the toilet, then I won't pay the rent.
   If I payed the rent, then you must have fixed the toilet.
   If I payed the rent, then you must not have fixed the toilet.
   If I didn't pay the rent, then you must have fixed the toilet.
   If I didn't pay the rent, then you must not have fixed the toilet.

   Some of those are truly strange...

6. Why is it that the sentence "If pigs can fly, I am the king of Mesopotamia." true?

   Unless we're talking about some celebrity bringing their pet Vietnamese pot-bellied pig into first class with them, or possibly a catapult of some type... The antecedant (the if part) is false, so Yay! I AM the

king of Mesopotamia!! Whoo-hooh! What? I'm not? Oh. But the if-then sentence is true. Bummer.

7. Express the statement $A \implies B$ using the Peirce arrow and/or the Scheffer stroke. (See Exercise **??** in the previous section.)

   You'll want to use $|$, the Scheffer stroke, aka NAND, because it's truth table contains three $T$'s and one $\phi$ – you'll just need to figure out which of its inputs to negate so as to make that one $\phi$ occur in the second row of the table instead of the first.

8. Find the contrapositives of the following sentences.

   (a) If you can't do the time, don't do the crime.

   (b) If you do well in school, you'll get a good job.

   (c) If you wish others to treat you in a certain way, you must treat others in that fashion.

   (d) If it's raining, there must be clouds.

   (e) If $a_n \leq b_n$, for all $n$ and $\sum_{n=0}^{\infty} b_n$ is a convergent series, then $\sum_{n=0}^{\infty} a_n$ is a convergent series.

   (a) If you do the crime, you must do the time.

   (b) If you don't have a good job, you must've done poorly in school.

   (c) If you don't treat others in a certain way, you can't hope for others to treat you in that fashion,

   (d) If there are no clouds, it can't be raining.

   (e) If $\sum_{n=0}^{\infty} a_n$ is not a convergent series, then either $a_n \leq b_n$, for some $n$ or $\sum_{n=0}^{\infty} b_n$ is not a convergent series.

9. What are the converse and inverse of "If you watch my back, I'll watch your back."?

   The converse is "If I watch your back, then you'll watch my back." (Sounds a little dopey doesn't it – likes its sort of a wishful thinking...) The inverse is "If you don't watch my back, then I won't watch your back." (Sounds less vapid, but it means the same thing...)

10. The integral test in Calculus is used to determine whether an infinite series converges or diverges: Suppose that $f(x)$ is a positive, decreasing, real-valued function with $\lim_{x\longrightarrow\infty} f(x) = 0$, if the improper integral $\int_0^\infty f(x)$ has a finite value, then the infinite series $\sum_{n=1}^\infty f(n)$ converges.

    The integral test should be envisioned by letting the series correspond to a right-hand Riemann sum for the integral, since the function is decreasing, a right-hand Riemann sum is an underestimate for the value of the integral, thus

    $$\sum_{n=1}^{\infty} f(n) < \int_0^\infty f(x).$$

    Discuss the meanings of and (where possible) provide justifications for the inverse, converse and contrapositive of the conditional statement in the integral test.

    The inverse says – if the integral isn't finite, then the series doesn't converge. You can cook-up a function that shows this to be false by (for example) creating one with vertical asymptotes that occur in between the integer $x$-values. Even one such pole can be enough to make the integral go infinite. The converse says that if the series converges, the integral must be finite. The counter-example we just discussed would work here too.

    The contrapositive says that if the series doesn't converge, then the integral must not be finite. If we were allowed to use discontinuous

functions, it isn't too hard to come up with an $f$ that actually has zero area under it – just make f be identically zero except at the integer x-values where it will take the same values as the terms of the series. But wait, the function we just described isn't "decreasing" – which is probably why that hypothesis was put in there!

11. On the Island of Knights and Knaves (see page **??**) you encounter two individuals named Locke and Demosthenes.

    Locke says, "Demosthenes is a knave."
    Demosthenes says "Locke and I are knights."

    Who is a knight and who a knave?

    Could Demosthenes be telling the truth?

## 2.3 Logical equivalences

### Exercises — 2.3

1. There are 3 operations used in basic algebra (addition, multiplication and exponentiation) and thus there are potentially 6 different distributive laws. State all 6 "laws" and determine which 2 are actually valid. (As an example, the distributive law of addition over multiplication would look like $x + (y \cdot z) = (x + y) \cdot (x + z)$, this isn't one of the true ones.)

These "laws" should probably be layed-out in a big 3 by 3 table. Such a table would of course have 9 cells, but we won't be using the cells on the diagonal because they would involve an operation distributing over itself. (That can't happen, can it?) I'm going to put a few of the entries in, and you do the rotation.

| | $+$ | $*$ | $\wedge$ |
|---|---|---|---|
| $+$ | $\emptyset$ | $x + (y * z)$ $= (x + y) * (x + z)$ | $x + (y^z)$ $= (x + y)^{(x+z)}$ |
| $*$ | $x * (y + z)$ $= (x * y) + (x * z)$ | $\emptyset$ | |
| $\wedge$ | | | $\emptyset$ |

2. Use truth tables to verify or disprove the following logical equivalences.

   (a) $(A \wedge B) \vee B \;\cong\; (A \vee B) \wedge B$

   (b) $A \wedge (B \vee \neg A) \;\cong\; A \wedge B$

   (c) $(A \wedge \neg B) \vee (\neg A \wedge \neg B) \cong (A \vee \neg B) \wedge (\neg A \vee \neg B)$

   (d) The absorption laws.

   You should be able to do these on your own.

3.

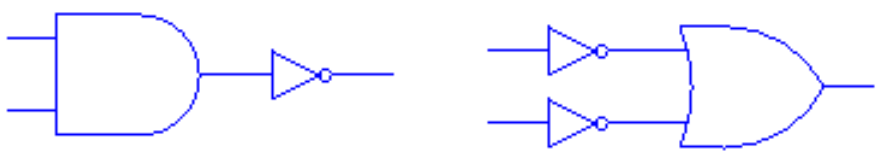

Draw pairs of related digital logic circuits that illustrate DeMorgan's laws.

   Here's the pair that shows the negation of an AND is the same as the OR of the same inputs negated.

4. Find the negation of each of the following and simplify as much as possible.

   (a) $(A \vee B) \iff C$

   (b) $(A \vee B) \implies (A \wedge B)$

   Neither of these is particularly amenable to simplification. Nor, perhaps, is it readily apparent what "simplify" means in this context! My interpretation is that we should look for a logically equivalent expression using the fewest number of operators and if possible *not* using the more complicated operators ( $\implies$ and $\iff$ ). However, if we try

to rewrite the first statement's negation using only $\wedge$, $\vee$ and $\neg$ we get things that look a lot more complicated than $(A \vee B) \iff \neg C$ – the quick way to negate a bicondiitonal is simply to negate one of its parts.

The second statement's negation turns out to be the same thing as exclusive or, so a particularly simple response would be to write $A \oplus B$ although that feels a bit like cheating, so maybe we should answer with $(A \vee B) \wedge \neg(A \wedge B)$ – but that answer is what we would get by simply applying the rule for negating a conditional and doing no further simplification.

5. Because a conditional sentence is equivalent to a certain disjunction, and because DeMorgan's law tells us that the negation of a disjunction is a conjunction, it follows that the negation of a conditional is a conjunction. Find denials (the negation of a sentence is often called its "denial") for each of the following conditionals.

   (a) "If you smoke, you'll get lung cancer."

   (b) "If a substance glitters, it is not necessarily gold."

   (c) "If there is smoke, there must also be fire."

   (d) "If a number is squared, the result is positive."

   (e) "If a matrix is square, it is invertible."

   (a) "You smoke and you haven't got lung cancer."

   (b) "A substance glitters and it is necessarily gold."

   (c) "There is smoke,and there isn't fire."

   (d) "A number is squared, and the result is not positive."

   (e) "A matrix is square and it is not invertible."

6. The so-called "ethic of reciprocity" is an idea that has come up in many of the world's religions and philosophies. Below are statements of the ethic from several sources. Discuss their logical meanings and determine which (if any) are logically equivalent.

   (a) "One should not behave towards others in a way which is disagreeable to oneself." Mencius Vii.A.4 (Hinduism)

   (b) "None of you [truly] believes until he wishes for his brother what he wishes for himself." Number 13 of Imam "Al-Nawawi's Forty Hadiths." (Islam)

   (c) "And as ye would that men should do to you, do ye also to them likewise." Luke 6:31, King James Version. (Christianity)

   (d) "What is hateful to you, do not to your fellow man. This is the law: all the rest is commentary." Talmud, Shabbat 31a. (Judaism)

   (e) "An it harm no one, do what thou wilt" (Wicca)

   (f) "What you would avoid suffering yourself, seek not to impose on others." (the Greek philosopher Epictetus – first century A.D.)

   (g) "Do not do unto others as you expect they should do unto you. Their tastes may not be the same." (the Irish playwright George Bernard Shaw – 20th century A.D.)

   The ones from Wicca and George Bernard Shaw are just there for laughs.

   For the remainder, you may want to contrast how restrictive they seem. For example the Christian version is (in my opinion) a lot stronger than the one from the Talmud – "treat others as you would want to be treated" restricts your actions both in terms of what you would like done to you and in terms of what you wouldn't like done to you; "Don't treat your fellows in a way that would be hateful to you." is leaving

you a lot more freedom of action, since it only prohibits you from doing those things you wouldn't want done to yourself to others. The Hindus, Epictetus and the Jews (and the Wiccans for that matter) seem to be expressing roughly the same sentiment – and promoting an ethic that is rather more easy for humans to conform to!

From a logical perspective it might be nice to define open sentences:

$$W(x, y) \;=\; \text{“x would want y done to him.”}$$

$$N(x, y) \;=\; \text{“x would not want y done to him.”}$$

$$D(x, y) \;=\; \text{“do y to x.”}$$

$$DD(x, y) \;=\; \text{“don't do y to x.”}$$

In which case, the aphorism from Luke would be

$$(W(you, y) \implies D(others, y)) \wedge (N(you, y) \implies DD(others, y))$$

7. You encounter two natives of the land of knights and knaves. Fill in an explanation for each line of the proofs of their identities.

   (a) Natasha says, “Boris is a knave.”
   Boris says, “Natasha and I are knights.”

**Claim:** Natasha is a knight, and Boris is a knave.

*Proof:* If Natasha is a knave, then Boris is a knight.
If Boris is a knight, then Natasha is a knight.
Therefore, if Natasha is a knave, then Natasha is a knight.
Hence Natasha is a knight.
Therefore, Boris is a knave.

Q.E.D.

(b) Bonaparte says "I am a knight and Wellington is a knave."
Wellington says "I would tell you that B is a knight."

**Claim:** Bonaparte is a knight and Wellington is a knave.

*Proof:* Either Wellington is a knave or Wellington is a knight.
If Wellington is a knight it follows that Bonaparte is a knight.
If Bonaparte is a knight then Wellington is a knave.
So, if Wellington is a knight then Wellington is a knave (which is impossible!)
Thus, Wellington is a knave.
Since Wellington is a knave, his statement "I would tell you that Bonaparte is a knight" is false.
So Wellington would in fact tell us that Bonaparte is a knave.
Since Wellington is a knave we conclude that Bonaparte is a knight.
Thus Bonaparte is a knight and Wellington is a knave (as claimed).

Q.E.D.

Here's the second one:

*Proof:* Either Wellington is a knave or Wellington is a knight.

It's either one thing or the other!

If Wellington is a knight it follows that Bonaparte is a knight.

That's what he said he would tell us and if he's a knight we can trust him.

If Bonaparte is a knight then Wellington is a knave.

True, because that is one of the things Bonaparte states.

So, if Wellington is a knight then Wellington is a knave (which is impossible!)

This is just summing up what was deduced above.

Thus, Wellington is a knave.

Because the other possibility leads to something *im*possible.

Since Wellington is a knave, his statement "I would tell you that Bonaparte is a knight" is false.

Knave's statements are always false!

So Wellington would in fact tell us that Bonaparte is a knave.

He was lying when he said he would tell us B is a knight.

Since Wellington is a knave we conclude that Bonaparte is a knight.

Wait, now I'm confused. . . can you do this part?

Thus Bonaparte is a knight and Wellington is a knave (as claimed).

Just summarizing.

Q.E.D.

## 2.4 Two-column proofs

### Exercises — 2.4

Write two-column proofs that verify each of the following logical equivalences.

1. $A \vee (A \wedge B) \;\cong\; A \wedge (A \vee B)$

2. $(A \wedge \neg B) \vee A \;\cong\; A$

3. $A \vee B \;\cong\; A \vee (\neg A \wedge B)$

4. $\neg(A \vee \neg B) \vee (\neg A \wedge \neg B) \;\cong\; \neg A$

5. $A \;\cong\; A \wedge ((A \vee \neg B) \vee (A \vee B))$

6. $(A \wedge \neg B) \wedge (\neg A \vee B \;\cong\; c$

7. $A \;\cong\; A \wedge (A \vee (A \wedge (B \vee C)))$

8. $\neg(A \wedge B) \wedge \neg(A \wedge C) \;\cong\; \neg A \vee (\neg B \wedge \neg C)$

Here's the last one:

*Proof:*

$\neg(A \wedge B) \wedge \neg(A \wedge C)$

DeMorgan's law (times 2)

$\equiv \quad (\neg A \vee \neg B) \wedge (\neg A \vee \neg C)$

Distributive law

$\equiv \quad \neg A \vee (\neg B \wedge \neg C)$

Q.E.D.

## 2.5 Quantified statements

### Exercises — 2.5

1. There is a common variant of the existential quantifier, $\exists!$, if you write $\exists!\, x,\ P(x)$ you are asserting that there is a *unique* element in the universe that makes $P(x)$ true. Determine how to negate the sentence $\exists!\, x,\ P(x)$.

   Unique existance is essentially saying that there is exactly 1 element of the universe of discourse that makes P(x) true. The negation of "there is exactly 1" is "there's either none, or at least 2".

   Is that enough of a hint?

2. The order in which quantifiers appear is important. Let $L(x, y)$ be the open sentence "$x$ is in love with $y$." Discuss the meanings of the following quantified statements and find their negations.

   (a) $\forall x\, \exists y\ L(x, y)$.

   (b) $\exists x\, \forall y\ L(x, y)$.

   (c) $\forall x\, \forall y\ L(x, y)$.

   (d) $\exists x\, \exists y\ L(x, y)$.

   (a) $\forall x\, \exists y\ L(x, y)$.

   This is a fairly optimistic statement "For everyone out there, there's somebody that they are in love with."

   (b) $\exists x\, \forall y\ L(x, y)$.

   This one, on the other hand, says something fairly strange: "There's someone who has fallen in love with every other human being." I don't know, maybe the Dalai Lama? Mother Theresa?... Anyway, do the last two for yourself.

(c) $\forall x \, \forall y \; L(x, y)$.

(d) $\exists x \, \exists y \; L(x, y)$.

Here's a couple of bonus questions. Two of the statments above have different meanings if you just interchange the order that the quantifiers appear in. What do the following mean (in contrast to the ones above)?

(e) $\exists y \, \forall x \; L(x, y)$.

(f) $\forall y \, \exists x \; L(x, y)$.

3. Determine a useful denial of:

$\forall \epsilon > 0 \, \exists \delta > 0 \, \forall x \, (|x - c| < \delta) \implies (|f(x) - l| < \epsilon)$.

The denial above gives a criterion for saying $\lim_{x \to c} f(x) \neq l$.

This is asking you to put a couple of things together. The first thing is that in negating a quantified statement, we get a new statement with all the quantified variables occuring in the same order but with $\forall$'s and $\exists$'s interchanged. The second issue is that the logical statement that appears after all the quantifiers needs to be negated. Since, in this statement we have a conditional, you must remember to negate that properly (its negation is a conjunction).

$\exists \epsilon > 0 \, \forall \delta > 0 \, \exists x \, (|x - c| < \delta) \wedge (|f(x) - l| \geq \epsilon)$.

4. A *Sophie Germain prime* is a prime number $p$ such that the corresponding odd number $2p + 1$ is also a prime. For example 11 is a Sophie Germain prime since $23 = 2 \cdot 11 + 1$ is also prime. Almost all Sophie Germain primes are congruent to $5 \pmod 6$, nevertheless, there are exceptions – so the statement "There are Sophie Germain primes that are not 5 mod 6." is true. Verify this.

The exceptions are very small prime numbers. You should be able to find them easily.

5. Alvin, Betty, and Charlie enter a cafeteria which offers three different entrees, turkey sandwich, veggie burger, and pizza; four different beverages, soda, water, coffee, and milk; and two types of desserts, pie and pudding. Alvin takes a turkey sandwich, a soda, and a pie. Betty takes a veggie burger, a soda, and a pie. Charlie takes a pizza and a soda. Based on this information, determine whether the following statements are true or false.

   (a) $\forall$ people $p$, $\exists$ dessert $d$ such that $p$ took $d$. false

   (b) $\exists$ person $p$ such that $\forall$ desserts $d$, $p$ did not take $d$. true

   (c) $\forall$ entrees $e$, $\exists$ person $p$ such that $p$ took $e$. true

   (d) $\exists$ entree $e$ such that $\forall$ people $p$, $p$ took $e$. false

   (e) $\forall$ people $p$, $p$ took a dessert $\iff$ $p$ did not take a pizza. true

   (f) Change one word of statement **??** so that it becomes true.
   entree $\longrightarrow$ beverage

   (g) Write down the negation of **??** and compare it to statement **??**. Hopefully you will see that they are the same! Does this make you want to modify one or both of your answers to **??** and **??**?
   $\exists$ person $p$ such that $\forall$ desserts $d$, $p$ did not take $d$. Yes I do. No, I got them right in the first place!

## 2.6 Deductive reasoning and Argument forms

### Exercises — 2.6

1. In the movie "Monty Python and the Holy Grail" we encounter a medieval villager who (with a bit of prompting) makes the following argument.

   If she weighs the same as a duck, then she's made of wood.
   If she's made of wood then she's a witch.
   Therefore, if she weighs the same as a duck, she's a witch.

   Which rule of inference is he using?

   This is what many people refer to as the transitive rule of implication. As an argument form it's known as "hypothetical syllogism."

2. In constructive dilemma, the antecedent of the conditional sentences are usually chosen to represent opposite alternatives. This allows us to introduce their disjunction as a tautology. Consider the following proof that there is never any reason to worry (found on the walls of an Irish pub).

   Either you are sick or you are well.
   If you are well there's nothing to worry about.
   If you are sick there are just two possibilities:
   Either you will get better or you will die.
   If you are going to get better there's nothing to worry about.
   If you are going to die there are just two possibilities:
   Either you will go to Heaven or to Hell.
   If you go to Heaven there is nothing to worry about. If you go to Hell, you'll be so busy shaking hands with all your friends there won't be time to worry ...

Identify the three tautologies that are introduced in this "proof."

Look at the lines that start with the word "Either."

3. For each of the following arguments, write it in symbolic form and determine which rules of inference are used.

   (a) You are either with us, or you're against us. And you don't appear to be with us. So, that means you're against us!

$$\begin{array}{ll} & W \vee A \\ & \neg W \\ \hline \therefore & A \end{array}$$

   This is "disjunctive syllogism."

   (b) All those who had cars escaped the flooding. Sandra had a car – therefore, Sandra escaped the flooding.

   Let $C(x)$ be the open sentence "x has a car" and let $E(x)$ be the open sentence "x escaped the flooding." This argument is actually the particular form of universal modus ponens: (See the final question in the next set of exercises.)

$$\begin{array}{ll} & \forall x, C(x) \implies E(x) \\ & C(\text{Sandra}) \\ \hline \therefore & E(\text{Sandra}) \end{array}$$

   At this stage in the game it would be perfectly fine to just identify this as modus ponens and not worry about the quantifiers that appear.

   (c) When Johnny goes to the casino, he always gambles 'til he goes broke. Today, Johnny has money, so Johnny hasn't been to the casino recently.

(d) (A non-constructive proof that there are irrational numbers $a$ and $b$ such that $a^b$ is rational.) Either $\sqrt{2}^{\sqrt{2}}$ is rational or it is irrational. If $\sqrt{2}^{\sqrt{2}}$ is rational, we let $a = b = \sqrt{2}$. Otherwise, we let $a = \sqrt{2}^{\sqrt{2}}$ and $b = \sqrt{2}$. (Since $\sqrt{2}^{\sqrt{2}^{\sqrt{2}}} = 2$, which is rational.) It follows that in either case, there are irrational numbers $a$ and $b$ such that $a^b$ is rational.

I'm leaving the last two for you to do. One small hint: both are valid forms.

## 2.7 Validity of arguments and common errors

### Exercises — 2.7

1. Determine the logical form of the following arguments. Use symbols to express that form and determine whether the form is valid or invalid. If the form is invalid, determine the type of error made. Comment on the soundness of the argument as well, in particular, determine whether any of the premises are questionable.

   (a) All who are guilty are in prison.
   George is not in prison.
   Therefore, George is not guilty.

   This looks like modus tollens. Let $G$ refer to "guilt" and $P$ refer to "in prison"

$$\begin{array}{ll} & \forall x, G(x) \implies P(x) \\ & \neg P(\text{George}) \\ \hline \therefore & \neg G(\text{George}) \end{array}$$

   You should note that while the form is valid, there is something terribly wrong with this argument. Is it really true that everyone who is guilty of a crime is in prison?

   (b) If one eats oranges one will have high levels of vitamin C.
   You do have high levels of vitamin C.
   Therefore, you must eat oranges.

   (c) All fish live in water.
   The mackerel is a fish.
   Therefore, the mackerel lives in water.

   (d) If you're lazy, don't take math courses.
   Everyone is lazy.
   Therefore, no one should take math courses.

(e) All fish live in water.
The octopus lives in water.
Therefore, the octopus is a fish.

(f) If a person goes into politics, they are a scoundrel.
Harold has gone into politics.
Therefore, Harold is a scoundrel.

2. Below is a rule of inference that we call extended elimination.

$$\begin{array}{ll} & (A \vee B) \vee C \\ & \neg A \\ & \neg B \\ \hline \therefore & C \end{array}$$

Use a truth table to verify that this rule is valid.

In the following truth table the predicate variables occupy the first 3 columns, the argument's premises are in the next three columns and the conclusion is in the right-most column. The truth values have already been filled-in. You only need to identify the critical rows and verify that the conclusion is true in those rows.

| $A$ | $B$ | $C$ | $(A \vee B) \vee C$ | $\neg A$ | $\neg B$ | $C$ |
|---|---|---|---|---|---|---|
| $T$ | $T$ | $T$ | $T$ | $\phi$ | $\phi$ | $T$ |
| $T$ | $T$ | $\phi$ | $T$ | $\phi$ | $\phi$ | $\phi$ |
| $T$ | $\phi$ | $T$ | $T$ | $\phi$ | $T$ | $T$ |
| $T$ | $\phi$ | $\phi$ | $T$ | $\phi$ | $T$ | $\phi$ |
| $\phi$ | $T$ | $T$ | $T$ | $T$ | $\phi$ | $T$ |
| $\phi$ | $T$ | $\phi$ | $T$ | $T$ | $\phi$ | $\phi$ |
| $\phi$ | $\phi$ | $T$ | $T$ | $T$ | $T$ | $T$ |
| $\phi$ | $\phi$ | $\phi$ | $\phi$ | $T$ | $T$ | $\phi$ |

3. If we allow quantifiers and open sentences in an argument form we get a couple of new argument forms. Arguments involving existentially quantified premises are rare – the new forms we are speaking of are called "universal modus ponens" and "universal modus tollens." The minor premises may also be quantified or they may involve particular elements of the universe of discourse – this leads us to distinguish argument subtypes that are termed "universal" and "particular."

   For example $\begin{array}{ll} & \forall x, A(x) \implies B(x) \\ & A(p) \\ \hline \therefore & B(p) \end{array}$ is the particular form of universal modus ponens (here, $p$ is not a variable – it stands for some particular element of the universe of discourse) and $\begin{array}{ll} & \forall x, A(x) \implies B(x) \\ & \forall x, \neg B(x) \\ \hline \therefore & \forall x, \neg A(x) \end{array}$ is the universal form of (universal) modus tollens.

   Reexamine the arguments from problem (1), determine their forms (including quantifiers) and whether they are universal or particular.

   Hint: All of them except for one are the particular form – number 4 is the exception.

   Here's an analysis of number 5:

   All fish live in water.
   The octopus lives in water.
   Therefore, the octopus is a fish.

   Let $F(x)$ be the open sentence "x is a fish" and let $W(x)$ be the open sentence "x lives in water."

   Our argument has the form

$$\begin{array}{ll} & \forall x, F(x) \implies W(x) \\ & W(\text{the octopus}) \\ \hline \therefore & F(\text{the octopus}) \end{array}$$

Clearly something is wrong – a converse error has been made – if everything that lived in water was necessarily a fish the argument would be OK (in fact it would then be the particular form of universal modus ponens). But that is the converse of the major premise given.

4. Identify the rule of inference being used.

   (a) The Buley Library is very tall.
   Therefore, either the Buley Library is very tall or it has many levels underground.

   disjunctive addition

   (b) The grass is green.
   The sky is blue.
   Therefore, the grass is green and the sky is blue.

   conjunctive addition

   (c) $g$ has order 3 or it has order 4.
   If $g$ has order 3, then $g$ has an inverse.
   If $g$ has order 4, then $g$ has an inverse.
   Therefore, $g$ has an inverse.

   constructive dilemma

   (d) $x$ is greater than 5 and $x$ is less than 53.
   Therefore, $x$ is less than 53.

   conjunctive simplification

   (e) If $a|b$, then $a$ is a perfect square.
   If $a|b$, then $b$ is a perfect square.
   Therefore, if $a|b$, then $a$ is a perfect square and $b$ is a perfect square.

   Note that the conclusion could be re-expressed as the conjunction of the two conditionals that are found in the premises. This is conjunctive addition with a bit of "window dressing."

5. Read the following proof that the sum of two odd numbers is even. Discuss the rules of inference used.

   *Proof:* Let $x$ and $y$ be odd numbers. Then $x = 2k + 1$ and $y = 2j + 1$ for some integers $j$ and $k$. By algebra,

   $$x + y = 2k + 1 + 2j + 1 = 2(k + j + 1).$$

   Note that $k+j+1$ is an integer because $k$ and $j$ are integers. Hence $x + y$ is even.

   Q.E.D.

   The definition for "odd" only involves the oddness of a single integer, but the first line of our proof is a conjunction claiming that $x$ and $y$ are both odd. It seems that two conjunctive simplifications, followed by applications of the definition, followed by a conjunctive addition have been used in order to go from the first sentence to the second.

6. Sometimes in constructing a proof we find it necessary to "weaken" an inequality. For example, we might have already deduced that $x < y$ but what we need in our argument is that $x \leq y$. It is okay to deduce $x \leq y$ from $x < y$ because the former is just shorthand for $x < y \vee x = y$. What rule of inference are we using in order to deduce that $x \leq y$ is true in this situation?

   disjunctive addition

# Chapter 3

# Proof techniques I — Standard methods

Even

$$\forall n \in \mathbb{Z},$$
$$n \text{ is even} \iff \exists k \in \mathbb{Z},\ n = 2k$$

Odd

$$\forall n \in \mathbb{Z},$$
$$n \text{ is odd} \iff \exists k \in \mathbb{Z},\ n = 2k + 1$$

Divisibility

$$\forall n \in \mathbb{Z}, \forall \quad d > 0 \in \mathbb{Z},$$
$$d \,|\, n \iff \exists k \in \mathbb{Z},\ n = kd$$

Floor

$$\forall x \in \mathbb{R},$$
$$y = \lfloor x \rfloor \iff y \in \mathbb{Z} \ \wedge \ y \leq x < y + 1$$

Ceiling

$$\forall x \in \mathbb{R},$$
$$y = \lceil x \rceil \iff y \in \mathbb{Z} \ \wedge \ y - 1 < x \leq y$$

Quotient-remainder theorem, Div and Mod

$$\forall n, d > 0 \in \mathbb{Z},$$
$$\exists! q, r \in \mathbb{Z},\ n = qd + r \ \wedge \ 0 \leq r < d$$
$$n \text{ div } d = q$$
$$n \bmod d = r$$

Prime

$$\forall p \in \mathbb{Z}$$
$$p \text{ is prime} \iff$$
$$(p > 1) \quad \wedge \quad (\forall x, y \in \mathbb{Z}^+,\ p = xy \implies x = 1 \vee y = 1)$$

Table 3.1: The definitions of elementary number theory restated.

## 3.1 Direct proofs of universal statements

### Exercises — 3.1

1. Every prime number greater than 3 is of one of the two forms $6k + 1$ or $6k + 5$. What statement(s) could be used as hypotheses in proving this theorem?

   Fill in the blanks:

   - $p$ is a _____ number, and
   - $p$ is greater than _____.

2. Prove that 129 is odd.

   All you have to do to show that some number is odd, is produce the integer $k$ that the definition of "odd" says has to exist. Hint: the same number could be used to prove that 128 is even.

3. Prove that the sum of two rational numbers is a rational number.

   You want to argue about the sum of two generic rational numbers. Maybe call them $a/b$ and $c/d$. The definition of "rational number" then tells you that $a$, $b$, $c$ and $d$ are integers and that neither $b$ nor $d$ are zero. You add these generic rational numbers in the usual way – put them over a common denominator and then add the numerators. One possible common denominator is $bd$, so we can express the sum as $(ad + bc)/(bd)$. You can finish off the argument from here: you need to show that this expression for the sum satisfies the definition of a rational number (quotient of integers w/ non-zero denominator). Also, write it all up a bit more formally...

4. Prove that the sum of an odd number and an even number is odd.

*Proof:* Suppose that $x$ is an odd number and $y$ is an even number. Since $x$ is odd there is an integer $k$ such that $x = 2k + 1$. Furthermore, since $y$ is even, there is an integer $m$ such that $y = 2m$. By substitution, we can express the sum $x+y$ as $x+y = (2k+1)+(2m) = 2(k+m)+1$. Since $k+m$ is an integer (the sum of integers is an integer) it follows that $x + y$ is odd.

Q.E.D.

5. Prove that if the sum of two integers is even, then so is their difference.

Hint: If we write $x + y$ for the sum of two integers that is even (so $x + y = 2k$ for some integer $k$), then we could subtract _____ from it in order to obtain $x - y$. Once you fill in that blank properly the flow of the argument should become apparent to you.

6. Prove that for every real number $x$, $\frac{2}{3} < x < \frac{3}{4} \implies \lfloor 12x \rfloor = 8$.

Begin your proof like so:

"Suppose that $x$ is a real number such that $\frac{2}{3} < x < \frac{3}{4}$."

You need to multiply all three parts of the inequality by something in order to "clear" the fractions. What should that be?

The definition for the floor of $12x$ will be satisfied if $8 \leq 12x < 9$ but unfortunately the work done previously will have deduced that $8 < 12x < 9$ is true. Don't just gloss over this discrepancy. Explain why one of these inequlities is implied by the other.

7. Prove that if $x$ is an odd integer, then $x^2$ is of the form $4k+1$ for some integer $k$.

You may be tempted to write "Since x is odd, it can be expressed as $x = 2k + 1$ where $k$ is an integer." This is slightly wrong since the variable $k$ is already being used in the statement of the theorem. But, except for replacing $k$ with some other variable (maybe $m$ or $j$?) that *is* a good way to get started. From there it's really just algebra until, eventually, you'll find out what $k$ really is.

8. Prove that for all integers $a$ and $b$, if $a$ is odd and $6 \mid (a+b)$, then $b$ is odd.

The premise that $6 \mid (a+b)$ is a bit of a red herring (a clue that is designed to mislead). The premise that you really need is that $a+b$ is even. Can you deduce that from what's given?

9. Prove that $\forall x \in \mathbb{R}\, x \notin \mathbb{Z} \implies \lfloor x \rfloor + \lfloor -x \rfloor = -1$.

*Proof:* Suppose that $x$ is a real number and $x \notin \mathbb{Z}$. Let $a = \lfloor x \rfloor$. By the definition of the floor function we have $a \in \mathbb{Z}$ and $a \leq x < a+1$. Since $x \notin \mathbb{Z}$ we know that $x \neq a$ so we may strengthen the inequality to $a < x < a+1$. Multiplying this inequality by $-1$ we obtain $-a > -x > -a-1$. This inequlity may be weakened to $-a > -x \geq -a-1$. Finally, note that (since $-a-1 \in \mathbb{Z}$ and $-a = (-a-1)+1$ we have shown that $\lfloor -x \rfloor = -a-1$. Thus, by substitution we have $\lfloor x \rfloor + \lfloor -x \rfloor = a + (-a-1) = -1$ as desired.

Q.E.D.

10. Define the *evenness* of an integer $n$ by:

$$\text{evenness}(n) = k \iff 2^k \,|\, n \wedge 2^{k+1} \nmid n$$

State and prove a theorem concerning the evenness of products.

Well, the statement is that the evenness of a product is the sum of the evennesses of the factors...

11. Suppose that $a$, $b$ and $c$ are integers such that $a \,|\, b$ and $b \,|\, c$. Prove that $a \,|\, c$.

This one is pretty straightforward. Be sure to not reuse any variables. Particularly, the fact that $a \,|\, b$ tells us (because of the definition of divisibility) that there is an integer $k$ such that $b = ak$. It is not okay to also use $k$ when converting the statement "$b \,|\, c$."

12. Suppose that $a$, $b$, $c$ and $d$ are integers with $a \neq c$. Further, suppose that $x$ is a real number satisfying the equation

$$\frac{ax+b}{cx+d} = 1.$$

Show that $x$ is rational. Where is the hypothesis $a \neq c$ used?

Cross multiply and solve for $x$. If you need to divide by an expression, it had better be non-zero!

13. Show that if two positive integers $a$ and $b$ satisfy $a \,|\, b$ *and* $b \,|\, a$ then they are equal.

From the definition of divisibility, you get two integers $j$ and $k$, such that $a = jb$ and $b = ka$. Substitute one of those into the other and ask yourself what the resulting equation says about $j$ and $k$. Can they be any old integers? Or, are there restrictions on their values?

## 3.2 More direct proofs

### Exercises — 3.2

1. Suppose you have a savings account which bears interest compounded monthly. The July statement shows a balance of \$ 2104.87 and the September statement shows a balance \$ 2125.97. What would be the balance on the (missing) August statement?

   A savings account where we are not depositing or withdrawing funds has a balance that is growing geometrically.

2. Recall that a quadratic equation $ax^2+bx+c=0$ has two real solutions if and only if the discriminant $b^2-4ac$ is positive. Prove that if $a$ and $c$ have different signs then the quadratic equation has two real solutions.

   You don't need all the hypotheses. If $a$ and $c$ have different signs, then $ac$ is a negative quantity

3. Prove that if $x^3-x^2$ is negative then $3x+4<7$.

   This follows very easily by the method of working backwards from the conclusion. Remember that when multiplying or dividing both sides of an inequality by some number, the direction of the inequality may reverse (unless we know the number involved is positive). Also, remember that we can't divide by zero, so if we are (just for example, don't know why I'm mentioning it really...) dividing both sides of an inequality by $x^2$ then we must treat the case where $x=0$ separately.

4. Prove that for all integers $a, b$, and $c$, if $a|b$ and $a|(b+c)$, then $a|c$.

5. Show that if $x$ is a positive real number, then $x+\frac{1}{x}\geq 2$.

   If you work backwards from the conclusion on this one, you should eventually come to the inequality $(x-1)^2\geq 0$. Notice that this inequality is always true – all squares are non-negative. When you go

to write-up your proof (writing things in the forward direction), you'll want to acknowledge this truth. Start with something like "Regardless of the value of $x$, the quantity $(x-1)^2$ is greater than or equal to zero as it is a perfect square."

6. Prove that for all real numbers $a, b$, and $c$, if $ac < 0$, then the quadratic equation $ax^2 + bx + c = 0$ has two real solutions.
   **Hint:** The quadratic equation $ax^2 + bx + c = 0$ has two real solutions if and only if $b^2 - 4ac > 0$ and $a \neq 0$.

   This is very similar to problem **??**.

7. Show that $\binom{n}{k} \cdot \binom{k}{r} = \binom{n}{r} \cdot \binom{n-r}{k-r}$ (for all integers $r$, $k$ and $n$ with $r \leq k \leq n$).

   Use the definition of the binomial coefficients as fractions involving factorials:
   E.g. $\binom{n}{k} = \dfrac{n!}{k!(n-k)!}$
   Write down the definitions, both of the left hand side and the right hand side and consider how you can convert one into the other.

8. In proving the *product rule* in Calculus using the definition of the derivative, we might start our proof with:

$$\frac{\mathrm{d}}{\mathrm{d}x}\left(f(x) \cdot g(x)\right)$$

$$= \lim_{h \longrightarrow 0} \frac{f(x+h) \cdot g(x+h) - f(x) \cdot g(x)}{h}$$

   The last two lines of our proof should be:

$$= \lim_{h \longrightarrow 0} \frac{f(x+h) - f(x)}{h} \cdot g(x) \; + \; f(x) \cdot \lim_{h \longrightarrow 0} \frac{g(x+h) - g(x)}{h}$$

$$= \frac{\mathrm{d}}{\mathrm{d}x}\left(f(x)\right) \cdot g(x) \;+\; f(x) \cdot \frac{\mathrm{d}}{\mathrm{d}x}\left(g(x)\right)$$

Fill in the rest of the proof.

The critical step is to subtract and add the same thing: $f(x)g(x+h)$ in the numerator of the fraction in the limit which gives the definition of $\frac{\mathrm{d}}{\mathrm{d}x}\left(f(x) \cdot g(x)\right)$. Also, you'll need to recall the laws of limits (like "the limit of a product is the product of the limits – provided both exist")

## 3.3 Indirect proofs: contradiction and contraposition

### Exercises — 3.3

1. Prove that if the cube of an integer is odd, then that integer is odd.

   The best hint for this problem is simply to write down the contrapositive statement. It is trivial to prove!

2. Prove that whenever a prime $p$ does not divide the square of an integer, it also doesn't divide the original integer. $(p \nmid x^2 \implies p \nmid x)$

   The contrapositive is $(p \mid x) \implies (p \mid x^2)$.

3. Prove (by contradiction) that there is no largest integer.

   Well, if there was a largest integer – let's call it $L$ (for largest) – then isn't $L+1$ an integer, and isn't it bigger? That's the main idea. A more formal proof might look like this:

   > *Proof:* Suppose (by way of contradiction) that there is a largest integer $L$. Then $L \in \mathbb{Z}$ and $\forall z \in \mathbb{Z}, L \geq z$. Consider the quantity $L+1$. Clearly $L+1$ is an integer (because it is the sum of two integers) and also $L+1 > L$. This is a contradiction so the original supposition is false. Hence there is no largest integer.
   >
   > Q.E.D.

4. Prove (by contradiction) that there is no smallest positive real number.

   Assume there was a smallest positive real number – might as well call it $s$ (for smallest) – what can we do to produce an even smaller number? (But be careful that it needs to remain positive – for instance $s-1$ won't work.)

5. Prove (by contradiction) that the sum of a rational and an irrational number is irrational.

   Suppose that x is rational and y is irrational and their sum (let's call it z) is also rational. Do some algebra to solve for y, and you will see that y (which is, by presumption, irrational) is also the difference of two rational numbers (and hence, rational – a contradiction.)

6. Prove (by contraposition) that for all integers $x$ and $y$, if $x + y$ is odd, then $x \neq y$.

   Well, the problem says to do this by contraposition, so let's write down the contrapositive:

$$\forall x, y \in \mathbb{Z},\ x = y \implies x + y \text{ is even.}$$

   But proving that is obvious!

7. Prove (by contraposition) that for all real numbers $a$ and $b$, if $ab$ is irrational, then $a$ is irrational or $b$ is irrational.

   The contrapositive would be:

$$\forall a, b \in \mathbb{R},\ (a \in \mathbb{Q} \wedge b \in \mathbb{Q}) \implies ab \in \mathbb{Q}.$$

   Wow! Haven't we proved that before?

8. A *Pythagorean triple* is a set of three natural numbers, $a$, $b$ and $c$, such that $a^2 + b^2 = c^2$. Prove that, in a Pythagorean triple, at least one of $a$ and $b$ is even. Use either a proof by contradiction or a proof by contraposition.

   If both $a$ and $b$ are odd then their squares will be 1 mod 4 – so the sum of their squares will be 2 mod 4. But $c^2$ can only be 0 or 1 mod 4, which gives us a contradiction.

9. Suppose you have 2 pairs of positive real numbers whose products are 1. That is, you have $(a, b)$ and $(c, d)$ in $\mathbb{R}^2$ satisfying $ab = cd = 1$. Prove that $a < c$ implies that $b > d$.

*Proof:* Suppose by way of contradiction that $a, b, c, d \in \mathbb{R}$ satisfy $ab = cd = 1$ and that $a < c$ and $b \leq d$. By multiplying the inequalities we get that $ab < cd$ which contradicts the assumption that both products are equal to 1 (and so must be equal to one another).

Q.E.D.

## 3.4 Disproofs

### Exercises — 3.4

1. Find a polynomial that assumes only prime values for a reasonably large range of inputs.

   It sort of depends on what is meant by "a reasonably large range of inputs." For example the polynomial $p(x) = 2x + 1$ gives primes three times in a row (at $x = 1, 2$ and 3). See if you can do better than that.

2. Find a counterexample to the conjecture that $\forall a, b, c \in \mathbb{Z}, a \mid bc \implies a \mid b \vee a \mid c$ using only powers of 2.

   The intent of the problem is that you find three numbers, $a$, $b$ and $c$, that are all powers of 2 and such that $a$ divides the product $bc$, but neither of the factors separately. For instance, if you pick $a = 16$, then you would need to choose $b$ and $c$ so that 16 doesn't divide evenly into them (they would need to be less than 16...) but so that their product *is* divisible by 16.

3. The alternating sum of factorials provides an interesting example of a sequence of integers.

$$1! = 1$$

$$2! - 1! = 1$$

$$3! - 2! + 1! = 5$$

$$4! - 3! + 2! - 1! = 19$$

et cetera

Are they all prime? (After the first two 1's.)

Here's some Sage code that would test this conjecture:

```
n=1
for i in [2..8]:
n = factorial(i) - n
show(factor(n))
```

Of course it turns out that going out to 8 isn't quite far enough...

4. It has been conjectured that whenever $p$ is prime, $2^p - 1$ is also prime. Find a minimal counterexample.

   I would definitely seek help at your friendly neighborhood CAS. In Sage you can loop over the first several prime nubmbers using the following syntax.

   ```
   for p in [2,3,5,7,11,13]:
   ```

   If you want to automate that somewhat, there is a Sage function that returns a list of all the primes in some range. So the following does the same thing.

   ```
   for p in primes(2,13):
   ```

5. True or false: The sum of any two irrational numbers is irrational. Prove your answer.

   This statement and the next are negations of one another. Your answers should reflect that.

6. True of false: There are two irrational numbers whose sum is rational. Prove your answer.

If a number is irrational, isn't its negative also irrational? That's actually a pretty huge hint.

7. True or false: The product of any two irrational numbers is irrational. Prove your answer.

   This one and the next are negations too. Aren't they?

8. True or false: There are two irrational numbers whose product is rational. Prove your answer.

   The two numbers *could* be equal couldn't they?

9. True or false: Whenever an integer $n$ is a divisor of the square of an integer, $m^2$, it follows that $n$ is a divisor of $m$ as well. (In symbols, $\forall n \in \mathbb{Z}, \forall m \in \mathbb{Z}, n \mid m^2 \implies n \mid m$.) Prove your answer.

   Hint: List all of the divisors of $36 = (2 \cdot 3)^2$. See if any of them are bigger than 6.

10. In an exercise in Section **??** we proved that the quadratic equation $ax^2 + bx + c = 0$ has two solutions if $ac < 0$. Find a counterexample which shows that this implication cannot be replaced with a biconditional.

    We'd want $ac$ to be positive (so $a$ and $c$ have the same sign) but nevertheless have $b^2 - 4ac > 0$. It seems that if we make $b$ sufficiently large that could happen.

## 3.5 Even more direct proofs: By cases and By exhaustion

### Exercises — 3.5

1. Prove that if $n$ is an odd number then $n^4 \pmod{16} = 1$.

   While one could perform fairly complicated arithmetic, expanding expression like $(16k + 13)^4$ and then regrouping to put it in the form $16q + 1$ (and one would need to do that work for each of the odd remainders modulo 16), that would be missing out on the true power of modular notation. In a " $\pmod{16}$" calculation one can simply ignore summands like $16k$ because they are $0 \pmod{16}$. Thus, for example,

   $$(16k + 7)^4 \pmod{16} = 7^4 \pmod{16} = 2401 \pmod{16} = 1.$$

   So, essentially one just needs to compute the 4th powers of $1, 3, 5, 7, 9, 11, 13$ and 15, and then reduce them modulo 16. An even greater economy is possible if one notes that (modulo 16) many of those cases are negatives of one another – so their 4th powers are equal.

2. Prove that every prime number other than 2 and 3 has the form $6q+1$ or $6q + 5$ for some integer $q$. (Hint: this problem involves thinking about cases as well as contrapositives.)

   It is probably obvious that the "cases" will be the possible remainders mod 6. Numbers of the form 6q+0 will be multiples of 6, so clearly not prime. The other forms that need to be eliminated are 6q+2, 6q+3, and 6q+4.

3. Show that the sum of any three consecutive integers is divisible by 3.

   Write the sum as $n + (n + 1) + (n + 2)$.

4. There is a graph known as $K_4$ that has 4 nodes and there is an edge between every pair of nodes. The pebbling number of $K_4$ has to be at least 4 since it would be possible to put one pebble on each of 3 nodes and not be able to reach the remaining node using pebbling moves. Show that the pebbling number of $K_4$ is actually 4.

   If there are two pebbles on any node we will be able to reach all the other nodes using pebbling moves (since every pair of nodes is connected).

5. Find the pebbling number of a graph whose nodes are the corners and whose edges are the, uhmm, edges of a cube.

   It should be clear that the pebbling number is at least $8 - 7$ pebbles could be distributed, one to a node, and the 8th node would be unreachable. It will be easier to play around with this if you figure out how to draw the cube graph "flattened-out" in the plane.

6. A *vampire number* is a $2n$ digit number $v$ that factors as $v = xy$ where $x$ and $y$ are $n$ digit numbers and the digits of $v$ are the union of the digits in $x$ and $y$ in some order. The numbers $x$ and $y$ are known as the "fangs" of $v$. To eliminate trivial cases, pairs of trailing zeros are disallowed.

   Show that there are no 2-digit vampire numbers.

   Show that there are seven 4-digit vampire numbers.

   The 2-digit challenge is do-able by hand (just barely). The 4 digit question certainly requires some computer assistance!

7. Lagrange's theorem on representation of integers as sums of squares says that every positive integer can be expressed as the sum of at most 4 squares. For example, $79 = 7^2 + 5^2 + 2^2 + 1^2$. Show (exhaustively) that 15 can not be represented using fewer than 4 squares.

Note that $15 = 3^2 + 2^2 + 1^2 + 1^2$. Also, if 15 were expressible as a sum of fewer than 4 squares, the squares involved would be 1, 4 and 9. It's really not that hard to try all the possibilities.

8. Show that there are exactly 15 numbers $x$ in the range $1 \leq x \leq 100$ that can't be represented using fewer than 4 squares.

   The following Sage code generates all the numbers up to 100 that *can* be written as the sum of at most 3 squares.

```
var('x y z')
a=[s^2 for s in [1..10]]
b=[s^2 for s in [0..10]]
s = []
for x in a:
   for y in b:
      for z in b:
         s = union(s,[x+y+z])
s = Set(s)
H=Set([1..100])
show(H.intersection(s))
```

9. The *trichotomy property* of the real numbers simply states that every real number is either positive or negative or zero. Trichotomy can be used to prove many statements by looking at the three cases that it guarantees. Develop a proof (by cases) that the square of any real number is non-negative.

   By trichotomy, x is either zero, negative, or positive. If x is zero, its square is zero. If x is negative, its square is positive. If x is positive, its square is also positive.

10. Consider the game called "binary determinant tic-tac-toe"[1] which is played by two players who alternately fill in the entries of a $3 \times 3$ array. Player One goes first, placing 1's in the array and player Zero goes second, placing 0's. Player One's goal is that the final array have determinant 1, and player Zero's goal is that the determinant be 0. The determinant calculations are carried out mod 2.

    Show that player Zero can always win a game of binary determinant tic-tac-toe by the method of exhaustion.

    If you know something about determinants it would help here. The determinant will be 0 if there are two identical rows (or columns) in the finished array. Also, if there is a row or column that is all zeros, player Zero wins too. Also, cyclically permuting either rows or columns has no effect on the determinant of a binary array. This means we lose no generality in assuming player One's first move goes (say) in the upper-left corner.

[1] This question was problem A4 in the 63rd annual William Lowell Putnam Mathematics Competition (2002). There are three collections of questions and answers from previous Putnam exams available from the MAA [**?**, **?**, **?**]

## 3.6 Proofs and disproofs of existential statements

### Exercises — 3.6

1. Show that there is a perfect square that is the sum of two perfect squares.

   Can you say "Pythagorean triple"? I thought you could.

2. Show that there is a perfect cube that is the sum of three perfect cubes.

   Hint: $6^3$ can be expressed as such a sum.

3. Show that the WOP doesn't hold in the integers. (This is an existence proof, you show that there is a subset of $\mathbb{Z}$ that doesn't have a smallest element.)

   How about even integers? Is there a smallest one? That's my example! You come up with a different one!

4. Show that the WOP doesn't hold in $\mathbb{Q}^+$.

   Consider the set $\{1, 1/2, 1/4, 1/8, \ldots\}$. Does it have a smallest element?

5. In the proof of Theorem **??** we weaseled out of showing that $d \mid b$. Fill in that part of the proof.

   Yeah, I'm going to keep weaseling...

6. Give a proof of the unique existence of $q$ and $r$ in the division algorithm.

   Unique existence proofs consist of two parts. First, just show existence. Then, show that if there were two of the things under consideration that they must in fact be equal.

7.

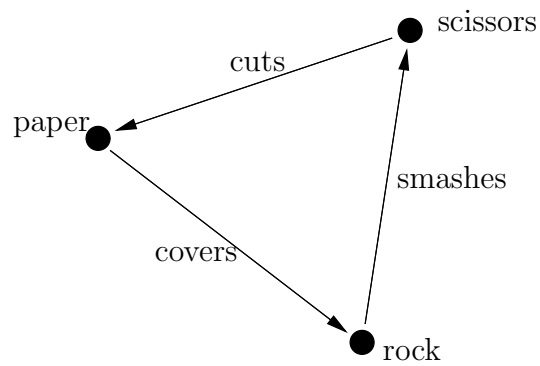

A *digraph* is a drawing containing a collection of points that are connected by arrows. The game known as *scissors-paper-rock* can be represented by a digraph that is *balanced* (each point has the same number of arrows going out as going in). Show that there is a balanced digraph having 5 points.

If at first you don't succeed...
try googling "scissor paper rock lizard spock."

# Chapter 4

# Sets

*No more turkey, but I'd like some more of the bread it ate. –Hank Ketcham*

## 4.1 Basic notions of set theory

### Exercises — 4.1

1. What is the power set of $\emptyset$? Hint: if you got the last exercise in the chapter you'd know that this power set has $2^0 = 1$ element.

   The power set of a set always includes the empty set as well as the whole set that we are forming the power set of. In this case they happen to coincide so $\mathcal{P}(\emptyset) = \{\emptyset\}$. Notice that $2^0 = 1$.

2. Try iterating the power set operator. What is $\mathcal{P}(\mathcal{P}(\emptyset))$? What is $\mathcal{P}(\mathcal{P}(\mathcal{P}(\emptyset)))$?

   I won't spoil you're fun, but as a check $\mathcal{P}(\mathcal{P}(\emptyset))$ should have 2 elements, and $\mathcal{P}(\mathcal{P}(\mathcal{P}(\emptyset)))$ should have 4.

3. Determine the following cardinalities.

   (a) $A = \{1, 2, \{3, 4, 5\}\}$ $\quad |A| =$_____

(b) $B = \{\{1, 2, 3, 4, 5\}\}$ $|B| =$_____

Three and one

4. What, in Logic, corresponds the notion $\emptyset$ in Set theory?

   A contradiction.

5. What, in Set theory, corresponds to the notion $t$ (a tautology) in Logic?

   The universe of discourse.

6. What is the truth set of the proposition $P(x) =$ "3 divides $x$ and 2 divides $x$"?

   The set of all multiples of 6.

7. Find a logical open sentence such that $\{0, 1, 4, 9, \ldots\}$ is its truth set.

   Many answers are possible. Perhaps the easiest is $\exists y \in \mathbb{Z}, x = y^2$.

8. How many singleton sets are there in the power set of $\{a, b, c, d, e\}$? "Doubleton" sets?

   5, 10

9. How many 8 element subsets are there in $\mathcal{P}(\{a, b, c, d, e, f, g, h, i, j, k, l, m, n, o, p\})$?

   $\binom{16}{8} = 12870$

10. How many singleton sets are there in the power set of $\{1, 2, 3, \ldots n\}$?

    $n$

## 4.2 Containment

### Exercises — 4.2

1. Insert either $\in$ or $\subseteq$ in the blanks in the following sentences (in order to produce true sentences).

   i) $1$ _____ $\{3, 2, 1, \{a, b\}\}$

   ii) $\{a\}$ _____ $\{a, \{a, b\}\}$

   iii) $\{a, b\}$ _____ $\{3, 2, 1, \{a, b\}\}$

   iv) $\{\{a, b\}\}$ _____ $\{a, \{a, b\}\}$

   $\in$, $\subseteq$, $\in$, $\subseteq$

2. Suppose that $p$ is a prime, for each $n$ in $\mathbb{Z}^+$, define the set $P_n = \{x \in \mathbb{Z}^+ \mid p^n \mid x\}$. Conjecture and prove a statement about the containments between these sets.

   When $p = 2$ we have seen these sets. $P_1$ is the even numbers, $P_2$ is the doubly-even numbers, etc.

3. Provide a counterexample to dispel the notion that a subset must have fewer elements than its superset.

   A subset is called *proper* if it is neither empty nor equal to the superset. If we are talking about finite sets then the proper subsets do indeed have fewer elements than the supersets. Among infinite sets it is possible to have proper subsets having the same number of elements as their superset, for example there are just as many even natural numbers as there are natural numbers all told.

4. We have seen that $A \subseteq B$ corresponds to $M_A \implies M_B$. What corresponds to the contrapositive statement?

   Turn "logical negation" into "set complement" and reverse the direction of the inclusion.

5. Determine two sets $A$ and $B$ such that both of the sentences $A \in B$ and $A \subseteq B$ are true.

The smallest example I can think of would be $A = \emptyset$ and $B = \{\emptyset\}$. You should come up with a different example.

6. Prove that the set of perfect fourth powers is contained in the set of perfect squares.

   It would probably be helpful to have precise definitions of the sets described in the problem.

   The fourth powers are

$$F = \{x \mid \exists y \in \mathbb{Z}, x = y^4\}.$$

   The squares are

$$S = \{x \mid \exists z \in \mathbb{Z}, x = z^2\}.$$

   To show that one set is contained in another, we need to show that the first set's membership criterion implies that of the second set.

## 4.3 Set operations

### Exercises — 4.3

1. Let $A = \{1, 2, \{1, 2\}, b\}$ and let $B = \{a, b, \{1, 2\}\}$. Find the following:

   (a) $A \cap B$ $\{b, \{1, 2\}\}$

   (b) $A \cup B$ $\{1, 2, a, b, \{1, 2\}\}$

   (c) $A \setminus B$ $\{1, 2\}$

   (d) $B \setminus A$ $\{a\}$

   (e) $A \triangle B$ $\{1, 2, a\}$

2. In a standard deck of playing cards one can distinguish sets based on face-value and/or suit. Let $A, 2, \ldots 9, 10, J, Q$ and $K$ represent the sets of cards having the various face-values. Also, let $\heartsuit$, $\spadesuit$, $\clubsuit$ and $\diamondsuit$ be the sets of cards having the possible suits. Find the following

   (a) $A \cap \heartsuit$ This is just the ace of hearts.

   (b) $A \cup \heartsuit$ All of the hearts and the other three aces

   (c) $J \cap (\spadesuit \cup \heartsuit)$ These two cards are known as the one-eyed jacks.

   (d) $K \cap \heartsuit$ The king of hearts, a.k.a. the suicide king.

   (e) $A \cap K$ $\emptyset$

   (f) $A \cup K$ Eight cards: all four kings and all four aces.

3. Do element-chasing proofs (show that an element is in the left-hand side if and only if it is in the right-hand side) to prove each of the following set equalities.

   (a) $\overline{A \cap B} \;=\; \overline{A} \cup \overline{B}$

   (b) $A \cup B \;=\; A \cup (\overline{A} \cap B)$

   (c) $A \triangle B \;=\; (A \cup B) \setminus (A \cap B)$

   (d) $(A \cup B) \setminus C \;=\; (A \setminus C) \cup (B \setminus C)$

   Here's the first one (although I'm omiting justifications for each step.

$$
\begin{aligned}
& x \in \overline{A \cap B} \\
\iff\; & \neg(x \in A \cap B) \\
\iff\; & \neg(x \in A \;\wedge\; x \in B) \\
\iff\; & \neg(x \in A) \;\vee\; \neg(x \in B) \\
\iff\; & x \in \overline{A} \;\vee\; x \in \overline{B} \\
\iff\; & x \in \overline{A} \cup \overline{B}
\end{aligned}
$$

4. For each positive integer $n$, we'll define an interval $I_n$ by

$$I_n = [-n, 1/n).$$

   Find the union and intersection of all the intervals in this infinite family.

$$\bigcup_{n \in \mathbb{N}} I_n \quad =$$

$$\bigcap_{n\in\mathbb{N}} I_n \quad =$$

To better understand what is going on, first figure out what the first three or four intervals actually are.

$$I_1 = \underline{\hspace{4cm}}$$

$$I_2 = \underline{\hspace{4cm}}$$

$$I_3 = \underline{\hspace{4cm}}$$

$$I_4 = \underline{\hspace{4cm}}$$

Any negative real number $r$ will be in the intersection only if $r \geq -1$. Certainly 0 is in the intersection since it is in each of the intervals. Are there any positive numbers in the intersection?

In order to be in the union a real number just needs to be in *one* of the intervals.

5. There is a set $X$ such that, for all sets $A$, we have $X \triangle A = A$. What is $X$?

6. There is a set $Y$ such that, for all sets $A$, we have $Y \triangle A = \overline{A}$. What is $Y$?

   One of the answers to the last two questions is $\emptyset$ and the other is $U$. Decide which is which.

7. In proving a set-theoretic identity, we are basically showing that two sets are equal. One reasonable way to proceed is to show that each is contained in the other. Prove that $A \cap (B \cup C) = (A \cap B) \cup (A \cap C)$ by showing that $A \cap (B \cup C) \subseteq (A \cap B) \cup (A \cap C)$ and $(A \cap B) \cup (A \cap C) \subseteq A \cap (B \cup C)$.

8. Prove that $A \cup (B \cap C) = (A \cup B) \cap (A \cup C)$ by showing that $A \cup (B \cap C) \subseteq (A \cup B) \cap (A \cup C)$ and $(A \cup B) \cap (A \cup C) \subseteq A \cup (B \cap C)$.

   This exercise, as well as the previous one, is really just about converting set-theoretic statements into their logical equivalents, applying some rules of logic that we've already verified, and then returning to a set-theoretic version of things.

9. Prove the set-theoretic versions of DeMorgan's laws using the technique discussed in the previous problems.

10. The previous technique (showing that $A = B$ by arguing that $A \subseteq B \ \wedge \ B \subseteq A$) will have an outline something like

    *Proof:* First we will show that $A \subseteq B$.
    Towards that end, suppose $x \in A$.

    $$\vdots$$

    Thus $x \in B$.

    Now, we will show that $B \subseteq A$.
    Suppose that $x \in B$.

    $$\vdots$$

    Thus $x \in A$.

    Therefore $A \subseteq B \ \wedge \ B \subseteq A$ so we conclude that $A = B$.

    Q.E.D.

    Formulate a proof that $A \triangle B \ = \ (A \cup B) \setminus (A \cap B)$.

    The definition of $A \triangle B$ is $(A \setminus B) \cup (B \setminus A)$. The definition of $X \setminus Y$ is $X \cap \overline{Y}$. Restating things in terms of $\cap$ and $\cup$ (and complementation) should help. So your first few lines should be:

Suppose $x \in A \triangle B$.

Then, by definition, $x \in (A \setminus B) \cup (B \setminus A)$.

So, $x \in (A \cap \overline{B}) \cup (B \cap \overline{A})$.

$\vdots$

| | Intersection version | Union version |
|---|---|---|
| Commutative laws | $A \cap B = B \cap A$ | $A \cup B = B \cup A$ |
| Associative laws | $A \cap (B \cap C) = (A \cap B) \cap C$ | $A \cup (B \cup C) = (A \cup B) \cup C$ |
| Distributive laws | $A \cap (B \cup C) = (A \cap B) \cup (A \cap C)$ | $A \cup (B \cap C) = (A \cup B) \cap (A \cup C)$ |
| DeMorgan's laws | $\overline{A \cap B} = \overline{A} \cup \overline{B}$ | $\overline{A \cup B} = \overline{A} \cap \overline{B}$ |
| Complementarity | $A \cap \overline{A} = \emptyset$ | $A \cup \overline{A} = U$ |
| Identity laws | $A \cap U = A$ | $A \cup \emptyset = A$ |
| Domination | $A \cap \emptyset = \emptyset$ | $A \cup U = U$ |
| Idempotence | $A \cap A = A$ | $A \cup A = A$ |
| Absorption | $A \cap (A \cup B) = A$ | $A \cup (A \cap B) = A$ |

Table 4.1: Basic set theoretic equalities.

## 4.4 Venn diagrams

### Exercises — 4.4

1. Venn diagrams are usually made using simple closed curves with no further restrictions. Try creating Venn diagrams for 3, 4 and 5 sets (in general position) using rectangular simple closed curves.

   I found it easier to experiment by making my drawings on graph paper. I never did manage to draw the 5 set Venn diagram with just rectangles... probably just a lack of persistence.

2. We call a curve *rectilinear* if it is made of line segments that meet at right angles. Use rectilinear simple closed curves to create a Venn diagram for 5 sets.

   Of course, rectangles are rectilinear, so one could use the solution from the previous problem (if, unlike me, you were persistant enough to find it). Otherwise, start with the 4 set diagram made with rectangles and use your 5th (rectilinear) curve to split each region into 2 – don't forget to split the region on the outside too.

3. Argue as to why rectilinear curves will suffice to build any Venn diagram.

   Fortunately the instructions don't say to *prove* that rectilinear curves will always suffice, so we can be less rigorous. Try to argue as to why it will alway be possible to add one more rectilinear curve to an existing Venn diagram and split every region into two.

4. Find the disjunctive normal form of $A \cap (B \cup C)$.

   $(A \cap B \cap \overline{C}) \cup (A \cap \overline{B} \cap C)$

5. Find the disjunctive normal form of $(A \triangle B) \triangle C$

It is $(A \cap \overline{B} \cap \overline{C}) \cup (\overline{A} \cap B \cap \overline{C}) \cup (\overline{A} \cap \overline{B} \cap C)$. Now find the disjunctive normal form of $A \triangle (B \triangle C)$.

6. The prototypes for the *modus ponens* and *modus tollens* argument forms are the following:

| | | |
|---|---|---|
| All men are mortal.<br>Socrates is a man.<br>Therefore Socrates is mortal. | and | All men are mortal.<br>Zeus is not mortal.<br>Therefore Zeus is not a man. |

Illustrate these arguments using Venn diagrams.

The statement "All men are mortal" would be interpreted on a Venn diagram by showing the set of "All men" as being entirely contained within the set of "mortal beings." Socrates is an element of the inner set. Zeus, on the other hand, lies outside of the outer set.

7. Use Venn diagrams to convince yourself of the validity of the following containment statement

$$(A \cap B) \cup (C \cap D) \subseteq (A \cup C) \cap (B \cup D).$$

Now prove it!

Obviously we'll need one of the 4-set Venn diagrams.

8. Use Venn diagrams to show that the following set equivalence is false.

$$(A \cup B) \cap (C \cup D) = (A \cup C) \cap (B \cup D)$$

After constructing Venn diagrams for both sets you should be able to see that there are 4 regions where they differ. One is $A \cap B \cap \overline{C} \cap \overline{D}$. What are the other three?

## 4.5 Russell's Paradox

### Exercises — 4.5

1. Verify that $(A \implies \neg A) \wedge (\neg A \implies A)$ is a logical contradiction in two ways: by filling out a truth table and using the laws of logical equivalence.

   In order to get started on this you'll need to convert the conditionals into equivalent disjunctions. Recall that $X \implies Y \equiv \neg X \vee Y$.

2. One way out of Russell's paradox is to declare that the collection of sets that don't contain themselves as elements is not a set itself. Explain how this circumvents the paradox.

   If it's not a set then it doesn't necessarily have to have the property that we can be *sure* whether an element is in it or not.

# Chapter 5

# Proof techniques II — Induction

## 5.1 The principle of mathematical induction

### Exercises — 5.1

1. Consider the sequence of number that are 1 greater than a multiple of 4. (Such numbers are of the form $4j + 1$.)

$$1, 5, 9, 13, 17, 21, 25, 29, \ldots$$

The sum of the first several numbers in this sequence can be expressed as a polynomial.

$$\sum_{j=0}^{n} 4j + 1 = 2n^2 + 3n + 1$$

Complete the following table in order to provide evidence that the formula above is correct.

| $n$ | $\sum_{j=0}^{n} 4j+1$ | $2n^2+3n+1$ |
|---|---|---|
| 0 | 1 | 1 |
| 1 | $1+5=6$ | $2\cdot 1^2+3\cdot 1+1=6$ |
| 2 | $1+5+9=$ 15 | $2\cdot 2^2+3\cdot 2+1=15$ |
| 3 | $1+5+9+13=28$ | $2\cdot 3^2+3\cdot 3+1=28$ |
| 4 | | |

I'm leaving the very last one for you to do.

2. What is wrong with the following inductive proof of "all horses are the same color."?

   **Theorem** Let $H$ be a set of $n$ horses, all horses in $H$ are the same color.

   *Proof:* We proceed by induction on $n$.

   **Basis:** Suppose $H$ is a set containing 1 horse. Clearly this horse is the same color as itself.

   **Inductive step:** Given a set of $k+1$ horses $H$ we can construct two sets of $k$ horses. Suppose $H = \{h_1, h_2, h_3, \ldots h_{k+1}\}$. Define $H_a = \{h_1, h_2, h_3, \ldots h_k\}$ (i.e. $H_a$ contains just the first $k$ horses) and $H_b = \{h_2, h_3, h_4, \ldots h_{k+1}\}$ (i.e. $H_b$ contains the last $k$ horses). By the inductive hypothesis both these sets contain horses that are "all the same color." Also, all the horses from $h_2$ to $h_k$ are in both sets so both $H_a$ and $H_b$ contain only horses of this (same) color. Finally, we conclude that all the horses in $H$ are the same color.

   Q.E.D.

Look carefully at the stage from $n = 2$ to $n = 3$.

3. For each of the following theorems, write the statement that must be proved for the basis – then prove it, if you can!

   (a) The sum of the first $n$ positive integers is $(n^2 + n)/2$.

   The sum of the first 0 positive integers is $(0^2 + 0)/2$. Or, if you prefer to start with something rather than nothing: The sum of the first 1 positive integers is $(1^2 + 1)/2$.

   (b) The sum of the first $n$ (positive) odd numbers is $n^2$.

   The sum of the first 0 positive odd numbers is $0^2$. Or, the sum of the first 1 positive odd numbers is $1^2$.

   (c) If $n$ coins are flipped, the probability that all of them are "heads" is $1/2^n$.

   If 1 coin is flipped, the the probability that it is "heads" is $1/2$. Or if we try it when $n = 0$, "If no coins are flipped the probability that all t=of them are heads is 1. Does that make sense to you? Is it reasonable that we would say it is 100% certain that all of the coins are heads in a set that doesn't contain *any* coins?

   (d) Every $2^n \times 2^n$ chessboard – with one square removed – can be tiled perfectly[1] by L-shaped trominoes. (A trominoe is like a domino but made up of 3 little squares. There are two kinds, straight 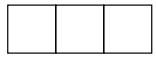 and L-shaped 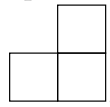 . This problem is only concerned with the L-shaped trominoes.)

   If $n = 1$ we have: "Every $2 \times 2$ chessboard – with one square removed can be tiled perfectly by L-shaped trominoes. This version is trivial to prove. Try formulating the $n = 0$ case.

[1] Here, "perfectly tiled" means that every trominoe covers 3 squares of the chessboard (nothing hangs over the edge) and that every square of the chessboard is covered by some trominoe.

4. Suppose that the rules of the game for PMI were changed so that one did the following:

   - Basis. Prove that $P(0)$ is true.
   - Inductive step. Prove that for all $k$, $P_k$ implies $P_{k+2}$

   Explain why this would not constitute a valid proof that $P_n$ holds for all natural numbers $n$. How could we change the basis in this outline to obtain a valid proof?

   In this modified version, $P(0)$ is not going to imply $P(1)$. and in fact, none of the odd numbered statements will be proven. If we change the basis so that we prove both $P(0$ and $P(1)$, all the even statements will be implied by $P(0$ being true and all the odd statements get forced because $P(1)$ is true.

## 5.2 Formulas for sums and products

### Exercises — 5.2

1. Write an inductive proof of the formula for the sum of the first $n$ cubes.

**Theorem.**

$$\forall n \in \mathbb{N},\ \sum_{k=1}^{n} k^3 \ = \ \left(\frac{n(n+1)}{2}\right)^2$$

*Proof:* (By mathematical induction)

**Base case:** $(n = 1)$ For the base case, note that when $n = 1$ we have

$$\sum_{k=1}^{n} k^3 \ = \ 1$$

and

$$\left(\frac{n(n+1)}{2}\right)^2 \ = \ 1.$$

**Inductive step:**

Suppose that $m > 1$ is an integer such that

$$\sum_{k=1}^{m} k^3 \ = \ \left(\frac{m(m+1)}{2}\right)^2$$

Add $(m+1)^3$ to both sides to obtain

$$(m+1)^3 + \sum_{k=1}^{m} k^3 \ = \ \left(\frac{m(m+1)}{2}\right)^2 + (m+1)^3.$$

Thus

$$\begin{aligned}
\sum_{k=1}^{m+1} k^3 &= \left(\frac{m^2(m+1)^2}{4}\right) + \frac{4(m+1)^3}{4} \\
&= \left(\frac{m^2(m+1)^2 + 4(m+1)^3}{4}\right) \\
&= \left(\frac{(m+1)^2(m^2 + 4(m+1))}{4}\right) \\
&= \left(\frac{(m+1)^2(m^2 + 4m + 4)}{4}\right) \\
&= \left(\frac{(m+1)^2(m+2)^2}{4}\right) \\
&= \left(\frac{(m+1)(m+2)}{2}\right)^2
\end{aligned}$$

Q.E.D.

2. Find a formula for the sum of the first $n$ fourth powers.

$$\frac{n \cdot (n+1) \cdot (2n+1) \cdot (3n^2 + 3n - 1)}{30}$$

3.

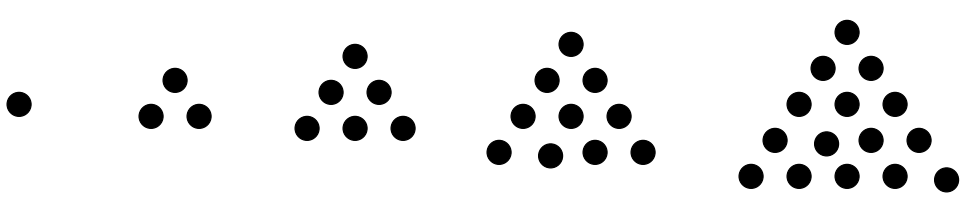

The sum of the first $n$ natural numbers is sometimes called the $n$-th triangular number $T_n$. Triangular numbers are so-named because one can represent them with triangular shaped arrangements of dots.

The first several triangular numbers are 1, 3, 6, 10, 15, et cetera.

Determine a formula for the sum of the first $n$ triangular numbers $\left(\sum_{i=1}^{n} T_i\right)$ and prove it using PMI.

The formula is $\frac{n(n+1)(n+2)}{6}$.

4. Consider the alternating sum of squares:

$$1$$
$$1-4=-3$$
$$1-4+9=6$$
$$1-4+9-16=-10$$
$$\text{et cetera}$$

Guess a general formula for $\sum_{i=1}^{n}(-1)^{i-1}i^2$, and prove it using PMI.

**Theorem.**

$$\forall n \in \mathbb{N},\ \sum_{i=1}^{n}(-1)^{i-1}i^2 \ = \ (-1)^{n-1}\frac{n(n+1)}{2}$$

*Proof:* (By mathematical induction)

**Base case:** $(n=1)$ For the base case, note that when $n=1$ we have

$$\sum_{i=1}^{n}(-1)^{i-1}i^2 \ = \ 1$$

and also

$$(-1)^{n-1}\frac{n(n+1)}{2} \ = \ 1.$$

**Inductive step:**

Suppose that $k>1$ is an integer such that

$$\sum_{i=1}^{k}(-1)^{i-1}i^2 \;=\; (-1)^{k-1}\frac{k(k+1)}{2}.$$

Adding $(-1)^k(k+1)^2$ to both sides gives

$$\begin{aligned}
\sum_{i=1}^{k+1}(-1)^{i-1}i^2 \;&=\; (-1)^{k-1}\frac{k(k+1)}{2} + (-1)^k(k+1)^2 \\
&=\; (-1)^{k-1}\frac{k(k+1)}{2} - (-1)^{k-1}(k+1)^2 \\
&=\; (-1)^{k-1}\left(\frac{k(k+1)}{2} - \frac{2(k+1)^2}{2}\right) \\
&=\; (-1)^{k}\left(\frac{2(k+1)^2}{2} - \frac{k(k+1)}{2}\right) \\
&=\; (-1)^{k}\frac{(k+1)(2(k+1)-k)}{2} \\
&=\; (-1)^{k}\frac{(k+1)(k+2)}{2}
\end{aligned}$$

Q.E.D.

5. Prove the following formula for a product.

$$\prod_{i=2}^{n}\left(1-\frac{1}{i}\right) = \frac{1}{n}$$

6. Prove $\displaystyle\sum_{j=0}^{n}(4j+1) \;=\; 2n^2+3n+1$ for all integers $n \geq 0$.

7. Prove $\displaystyle\sum_{i=1}^{n}\frac{1}{(2i-1)(2i+1)} \;=\; \frac{n}{2n+1}$ for all natural numbers $n$.

8. The *Fibonacci numbers* are a sequence of integers defined by the rule that a number in the sequence is the sum of the two that precede it.

$$F_{n+2} = F_n + F_{n+1}$$

The first two Fibonacci numbers (actually the zeroth and the first) are both 1.

Thus, the first several Fibonacci numbers are

$$F_0 = 1, F_1 = 1, F_2 = 2, F_3 = 3, F_4 = 5, F_5 = 8, F_6 = 13, F_7 = 21, \text{ et cetera}$$

Use mathematical induction to prove the following formula involving Fibonacci numbers.

$$\sum_{i=0}^{n} (F_i)^2 \;=\; F_n \cdot F_{n+1}$$

## 5.3 Divisibility statements and other proofs using PMI

### Exercises — 5.3

Give inductive proofs of the following

1. $\forall x \in \mathbb{N},\ 3 \,|\, x^3 - x$
2. $\forall x \in \mathbb{N},\ 3 \,|\, x^3 + 5x$
3. $\forall x \in \mathbb{N},\ 11 \,|\, x^{11} + 10x$
4. $\forall n \in \mathbb{N},\ 3 \,|\, 4^n - 1$
5. $\forall n \in \mathbb{N},\ 6 \,|\, (3n^2 + 3n - 12)$
6. $\forall n \in \mathbb{N},\ 5 \,|\, (n^5 - 5n^3 + 14n$
7. $\forall n \in \mathbb{N},\ 4 \,|\, (13^n + 4n - 1)$
8. $\forall n \in \mathbb{N},\ 7 \,|\, 8^n + 6$
9. $\forall n \in \mathbb{N},\ 6 \,|\, 2n^3 - 2n - 14$
10. $\forall n \geq 3 \in \mathbb{N},\ 3n^2 + 3n + 1 < 2n^3$
11. $\forall n > 3 \in \mathbb{N},\ n^3 < 3^n$
12. $\forall n \geq 3 \in \mathbb{N},\ n^3 + 3 > n^2 + 3n + 1$
13. $\forall x \geq 4 \in \mathbb{N},\ x^2 2^x \leq 4^x$

## 5.4 The strong form of mathematical induction

### Exercises — 5.4

Give inductive proofs of the following

1. A "postage stamp problem" is a problem that (typically) asks us to determine what total postage values can be produced using two sorts of stamps. Suppose that you have 3¢ stamps and 7¢ stamps, show (using strong induction) that any postage value 12¢ or higher can be achieved. That is,

$$\forall n \in \mathbb{N}, n \geq 12 \implies \exists x, y \in \mathbb{N}, n = 3x + 7y.$$

2. Show that any integer postage of 12¢ or more can be made using only 4¢ and 5¢ stamps.

3. The polynomial equation $x^2 = x + 1$ has two solutions, $\alpha = \frac{1+\sqrt{5}}{2}$ and $\beta = \frac{1-\sqrt{5}}{2}$. Show that the Fibonacci number $F_n$ is less than or equal to $\alpha^n$ for all $n \geq 0$.

# Chapter 6

# Relations and functions

## 6.1 Relations

### Exercises — 6.1

1. The *lexicographic order*, $<_{\text{lex}}$, is a relation on the set of all words, where $x <_{\text{lex}} y$ means that $x$ would come before $y$ in the dictionary. Consider just the three letter words like "iff", "fig", "the", et cetera. Come up with a usable definition for $x_1x_2x_3 <_{\text{lex}} y_1y_2y_3$.

2. What is the graph of "=" in $\mathbb{R} \times \mathbb{R}$?

3. The *inverse* of a relation $\mathsf{R}$ is denoted $\mathsf{R}^{-1}$. It contains exactly the same ordered pairs as $\mathsf{R}$ but with the order switched. (So technically, they aren't *exactly* the same ordered pairs ...)

$$\mathsf{R}^{-1} = \{(b, a) \mid (a, b) \in \mathsf{R}\}$$

   Define a relation $\mathsf{S}$ on $\mathbb{R} \times \mathbb{R}$ by $\mathsf{S} = \{(x, y) \mid y = \sin x\}$. What is $\mathsf{S}^{-1}$? Draw a single graph containing $\mathsf{S}$ and $\mathsf{S}^{-1}$.

4. The "socks and shoes" rule is a very silly little mnemonic for remembering how to invert a composition. If we think of undoing the process of putting on our socks and shoes (that's socks first, then shoes) we have to first remove our shoes, *then* take off our socks.

   The socks and shoes rule is valid for relations as well.

   Prove that $(\mathsf{S} \circ \mathsf{R})^{-1} = \mathsf{R}^{-1} \circ \mathsf{S}^{-1}$.

## 6.2 Properties of relations

### Exercises — 6.2

1. Consider the relation $\mathsf{S}$ defined by $\mathsf{S} = \{(x, y) \mid x \text{ is smarter than } y\}$. Is $\mathsf{S}$ symmetric or anti-symmetric? Explain.

2. Consider the relation $\mathsf{A}$ defined by $\mathsf{A} = \{(x, y) \mid x \text{ has the same astrological sign as } y\}$. Is $\mathsf{A}$ symmetric or anti-symmetric? Explain.

3. Explain why both of the relations just described (in problems 1 and 2) have the transitive property.

4. For each of the five properties, name a relation that has it and a relation that doesn't.

## 6.3 Equivalence relations

### Exercises — 6.3

1. Consider the relation $\mathsf{A}$ defined by $\mathsf{A} = \{(x, y) \mid x \text{ has the same astrological sign as } y\}$. Show that $\mathsf{A}$ is an equivalence relation. What equivalence class under $\mathsf{A}$ do you belong to?

2. Define a relation $\square$ on the integers by $x \square y \iff x^2 = y^2$. Show that $\square$ is an equivalence relation. List the equivalence classes $x/\square$ for $0 \leq x \leq 5$.

3. Define a relation $\mathsf{A}$ on the set of all words by

$$w_1 \mathsf{A} w_2 \iff w_1 \text{ is an anagram of } w_2.$$

   Show that $\mathsf{A}$ is an equivalence relation. (Words are anagrams if the letters of one can be re-arranged to form the other. For example, 'ART' and 'RAT' are anagrams.)

4.

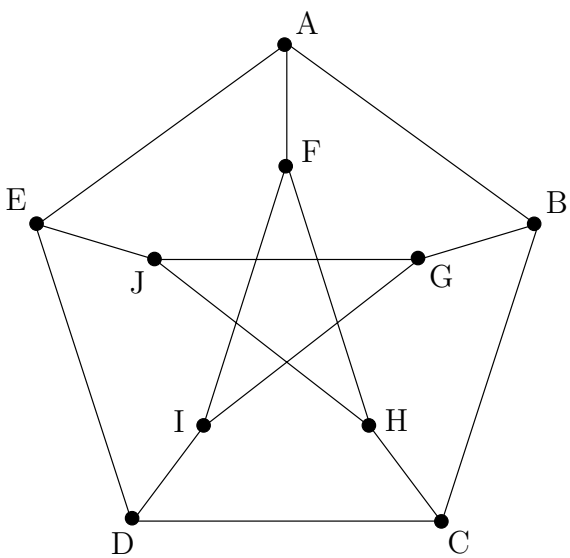

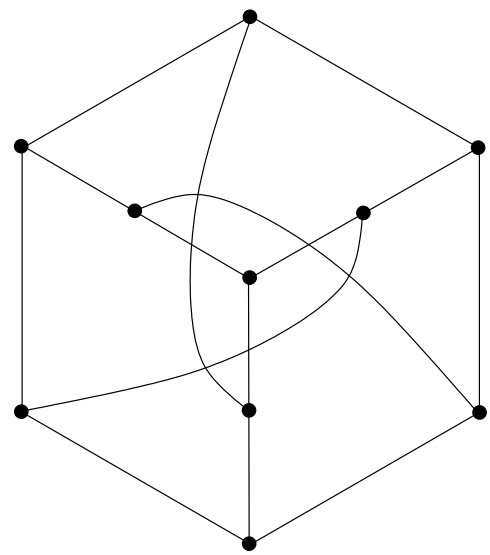

The two diagrams below both show a famous graph known as the Petersen graph. The picture on the left is the usual representation which emphasizes its five-fold symmetry. The picture on the right highlights the fact that the Petersen graph also has a three-fold symmetry. Label the right-hand diagram using the same letters (A through J) in order to show that these two representations are truly isomorphic.

5. We will use the symbol $\mathbb{Z}^*$ to refer to the set of all integers *except* 0. Define a relation $\mathsf{Q}$ on the set of all pairs in $\mathbb{Z} \times \mathbb{Z}^*$ (pairs of integers where the second coordinate is non-zero) by $(a, b)\mathsf{Q}(c, d) \iff ad = bc$. Show that $\mathsf{Q}$ is an equivalence relation.

6. The relation $\mathsf{Q}$ defined in the previous problem partitions the set of all pairs of integers into an interesting set of equivalence classes. Explain why

$$\mathbb{Q} \quad = \quad (\mathbb{Z} \times \mathbb{Z}^*)/\mathsf{Q}.$$

   Ultimately, this is the "right" definition of the set of rational numbers!

7. Reflect back on the proof in problem 5. Note that we were fairly careful in assuring that the second coordinate in the ordered pairs is non-zero. (This was the whole reason for introducing the $\mathbb{Z}^*$ notation.) At what point in the argument did you use this hypothesis?

## 6.4 Ordering relations

### Exercises — 6.4

1. In population ecology there is a partial order "predates" which basically means that one organism feeds upon another. Strictly speaking this relation is not transitive; however, if we take the point of view that when a wolf eats a sheep, it is also eating some of the grass that the sheep has fed upon, we see that in a certain sense it is transitive. A chain in this partial order is called a "food chain" and so-called apex predators are said to "sit atop the food chain". Thus "apex predator" is a term for a maximal element in this poset. When poisons such as mercury and PCBs are introduced into an ecosystem, they tend to collect disproportionately in the apex predators – which is why pregnant women and young children should not eat shark or tuna but sardines are fine.

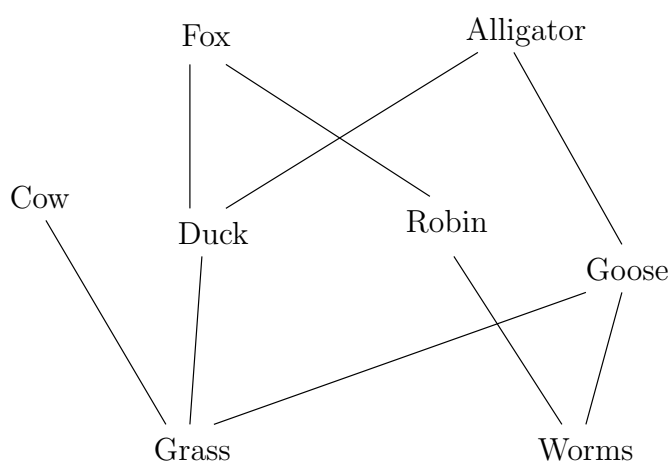

   Below is a small example of an ecology partially ordered by "predates"

   Find the largest antichain in this poset.

2. Referring to the poset given in exercise 1, match the following.

| | |
|---|---|
| 1. An (non-maximal) antichain | a. Grass |
| 2. A maximal antichain | b. Goose |
| 3. A maximal element | c. Fox |
| 4. A (non-maximal) chain | d. $\{\text{Grass}, \text{Duck}\}$ |
| 5. A maximal chain | e. There isn't one! |
| 6. A cover for "Worms" | f. $\{\text{Fox}, \text{Alligator}, \text{Cow}\}$ |
| 7. A least element | g. $\{\text{Cow}, \text{Duck}, \text{Robin}, \text{Goose}\}$ |
| 8. A minimal element | h. $\{\text{Worms}, \text{Robin}, \text{Fox}\}$ |

3.

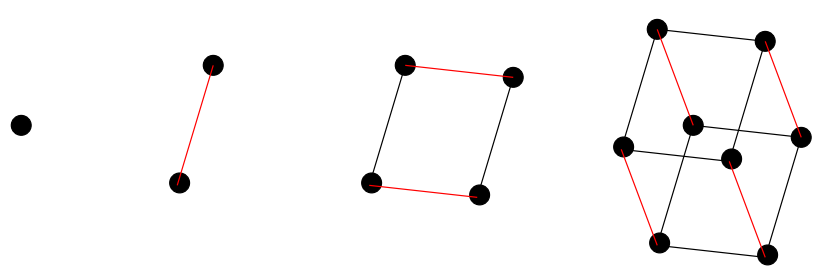

The graph of the edges of a cube is one in an infinite sequence of graphs. These graphs are defined recursively by "Make two copies of the previous graph then join corresponding nodes in the two copies with edges." The 0-dimensional 'cube' is just a single point. The 1-dimensional cube is a single edge with a node at either end. The 2-dimensional cube is actually a square and the 3-dimensional cube is what we usually mean when we say "cube."

Make a careful drawing of a *hypercube* – which is the name of the graph that follows the ordinary cube in this sequence.

4. Label the nodes of a hypercube with the divisors of 210 in order to produce a Hasse diagram of the poset determined by the divisibility relation.

5. Label the nodes of a hypercube with the subsets of $\{a, b, c, d\}$ in order to produce a Hasse diagram of the poset determined by the subset containment relation.

6. Complete a Hasse diagram for the poset of divisors of 11025 (partially ordered by divisibility).

7. Find a collection of sets so that, when they are partially ordered by $\subseteq$, we obtain the same Hasse diagram as in the previous problem.

## 6.5 Functions

### Exercises — 6.5

1. For each of the following functions, give its domain, range and a possible codomain.

   (a) $f(x) = \sin(x)$

   (b) $g(x) = e^x$

   (c) $h(x) = x^2$

   (d) $m(x) = \frac{x^2+1}{x^2-1}$

   (e) $n(x) = \lfloor x \rfloor$

   (f) $p(x) = \langle \cos(x), \sin(x) \rangle$

2. Find a bijection from the set of odd squares, $\{1, 9, 25, 49, \ldots\}$, to the non-negative integers, $\mathbb{Z}^{\text{noneg}} = \{0, 1, 2, 3, \ldots\}$. Prove that the function you just determined is both injective and surjective. Find the inverse function of the bijection above.

3. The natural logarithm function $\ln(x)$ is defined by a definite integral with the variable $x$ in the upper limit.

$$\ln(x) = \int_{t=1}^{x} \frac{1}{t}\, \mathrm{d}t.$$

   From this definition we can deduce that $\ln(x)$ is strictly increasing on its entire domain, $(0, \infty)$. Why is this true?

   We can use the above definition with $x = 2$ to find the value of $\ln(2) \approx .693$. We will also take as given the following rule (which is valid for all logarithmic functions).

$$\ln(a^b) = b \ln(a)$$

Use the above information to show that there is neither an upper bound nor a lower bound for the values of the natural logarithm. These facts together with the information that ln is strictly increasing show that $\mathrm{Rng}(\ln) = \mathbb{R}$.

4. Georg Cantor developed a systematic way of listing the rational numbers. By "listing" a set one is actually developing a bijection from $\mathbb{N}$ to that set. The method known as "Cantor's Snake" creates a bijection from the naturals to the non-negative rationals. First we create an infinite table whose rows are indexed by positive integers and whose columns are indexed by non-negative integers – the entries in this table are rational numbers of the form "column index" / "row index." We then follow a snake-like path that zig-zags across this table – whenever we encounter a rational number that we haven't seen before (in lower terms) we write it down. This is indicated in the diagram below by circling the entries.

   Effectively this gives us a function $f$ which produces the rational number that would be found in a given position in this list. For example $f(1) = 0/1, f(2) = 1/1$ and $f(5) = 1/3$.

   What is $f(26)$? What is $f(30)$? What is $f^{-1}(3/4)$? What is $f^{-1}(6/7)$?

| | 0 | 1 | 2 | 3 | 4 | 5 | 6 | 7 | 8 |
|---|---|---|---|---|---|---|---|---|---|
| 1 | 0/1 | 1/1 | 2/1 | 3/1 | 4/1 | 5/1 | 6/1 | 7/1 | 8/1 |
| 2 | 0/2 | 1/2 | 2/2 | 3/2 | 4/2 | 5/2 | 6/2 | 7/2 | 8/2 |
| 3 | 0/3 | 1/3 | 2/3 | 3/3 | 4/3 | 5/3 | 6/3 | 7/3 | 8/3 |
| 4 | 0/4 | 1/4 | 2/4 | 3/4 | 4/4 | 5/4 | 6/4 | 7/4 | 8/4 |
| 5 | 0/5 | 1/5 | 2/5 | 3/5 | 4/5 | 5/5 | 6/5 | 7/5 | 8/5 |
| 6 | 0/6 | 1/6 | 2/6 | 3/6 | 4/6 | 5/6 | 6/6 | 7/6 | 8/6 |
| 7 | 0/7 | 1/7 | 2/7 | 3/7 | 4/7 | 5/7 | 6/7 | 7/7 | 8/7 |
| 8 | 0/8 | 1/8 | 2/8 | 3/8 | 4/8 | 5/8 | 6/8 | 7/8 | 8/8 |

## 6.6 Special functions

### Exercises — 6.6

1. The $n$-th triangular number, denoted $T(n)$, is given by the formula $T(n) = (n^2 + n)/2$. If we regard this formula as a function from $\mathbb{R}$ to $\mathbb{R}$, it fails the horizontal line test and so it is not invertible. Find a suitable restriction so that T is invertible.

2. The usual algebraic procedure for inverting $T(x) = (x^2+x)/2$ fails. Use your knowledge of the geometry of functions and their inverses to find a formula for the inverse. (Hint: it may be instructive to first invert the simpler formula $S(x) = x^2/2$ — this will get you the right vertical scaling factor.)

3. What is $\pi_2(W(t))$?

4. Find a right inverse for $f(x) = |x|$.

5. In three-dimensional space we have projection functions that go onto the three coordinate axes ($\pi_1$, $\pi_2$ and $\pi_3$) and we also have projections onto coordinate planes. For example, $\pi_{12} : \mathbb{R} \times \mathbb{R} \times \mathbb{R} \longrightarrow \mathbb{R} \times \mathbb{R}$, defined by

$$\pi_{12}((x, y, z)) = (x, y)$$

   is the projection onto the $x$–$y$ coordinate plane.

   The triple of functions $(\cos t, \sin t, t)$ is a parametric expression for a helix. Let $H = \{(\cos t, \sin t, t) \mid t \in \mathbb{R}\}$ be the set of all points on the helix. What is the set $\pi_{12}(H)$ ? What are the sets $\pi_{13}(H)$ and $\pi_{23}(H)$?

6. Consider the set $\{1, 2, 3, \ldots, 10\}$. Express the characteristic function of the subset $S = \{1, 2, 3\}$ as a set of ordered pairs.

7. If $S$ and $T$ are subsets of a set $D$, what is the product of their characteristic functions $1_S \cdot 1_T$ ?

8. Evaluate the sum

$$\sum_{i=1}^{10} \frac{1}{i} \cdot [i \text{ is prime}].$$

# Chapter 7

# Proof techniques III — Combinatorics

## 7.1 Counting

1. Determine the number of entries in the following sequences.

   (a) $(999, 1000, 1001, \ldots 2006)$

   (b) $(13, 15, 17, \ldots 199)$

   (c) $(13, 19, 25, \ldots 601)$

   (d) $(5, 10, 17, 26, 37, \ldots 122)$

   (e) $(27, 64, 125, 216, \ldots 8000)$

   (f) $(7, 11, 19, 35, 67, \ldots 131075)$

2. How many "full houses" are there in Yahtzee? (A full house is a pair together with a three-of-a-kind.)

3. In how many ways can you get "two pairs" in Yahtzee?

4. Prove that the binomial coefficients $\binom{n+k-1}{k}$ and $\binom{n+k-1}{n-1}$ are equal.

5. The "Cryptographer's alphabet" is used to supply small examples in coding and cryptography. It consists of the first 6 letters, $\{a, b, c, d, e, f\}$. How many "words" of length up to 6 can be made with this alphabet? (A word need not actually be a word in English, for example both "fed" and "dfe" would be words in the sense we are using the term.)

6. How many "words" are there of length 4, with distinct letters from the Cryptographer's alphabet, in which the letters appear in increasing order alphabetically? ("Acef" would be one such word, but "cafe" would not.)

7. How many "words" are there of length 4 from the Cryptographer's alphabet, with repeated letters allowed, in which the letters appear in non-decreasing order alphabetically?

8. How many subsets does a finite set have?

9. How many handshakes will transpire when $n$ people first meet?

10. How many functions are there from a set of size $n$ to a set of size $m$?

11. How many relations are there from a set of size $n$ to a set of size $m$?

## 7.2 Parity and Counting arguments

### Exercises — 7.2

1.

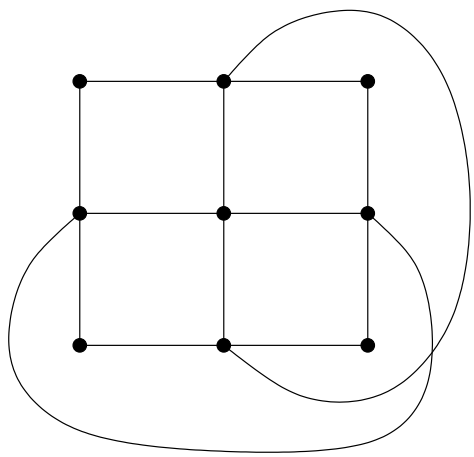

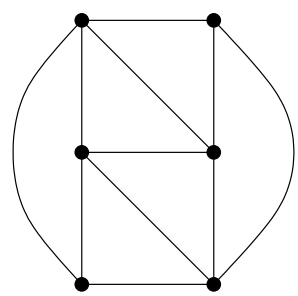

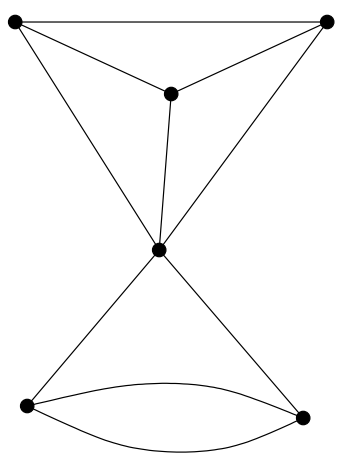

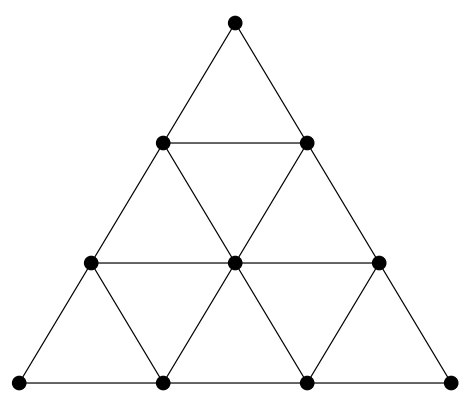

A walking tour of Königsberg such as is described in this section, or more generally, a circuit through an arbitrary graph that crosses each edge precisely once and begins and ends at the same node is known as an *Eulerian circuit*. An *Eulerian path* also crosses every edge of a graph exactly once but it begins and ends at distinct nodes. For each of the following graphs determine whether an Eulerian circuit or path is possible, and if so, draw it.

2. Complete the proof of the fact that "Every graph has an even number of odd nodes."

3. Provide an argument as to why an $8 \times 8$ chessboard with two squares pruned from diagonally opposite corners cannot be tiled with dominoes.

4. Prove that, if $n$ is odd, any $n \times n$ chessboard with a square the same color as one of its corners pruned can be tiled by dominoes.

5.

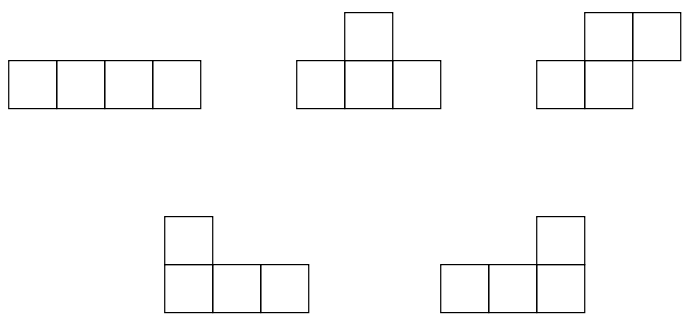

The five tetrominoes (familiar to players of the video game Tetris) are relatives of dominoes made up of four small squares.

All together these five tetrominoes contain 20 squares so it is conceivable that they could be used to tile a $4 \times 5$ chessboard. Prove that this is actually impossible.

6. State necessary and sufficient conditions for the existence of an Eulerian circuit in a graph.

7. State necessary and sufficient conditions for the existence of an Eulerian path in a graph.

8. Construct magic squares of order 4 and 5.

9.

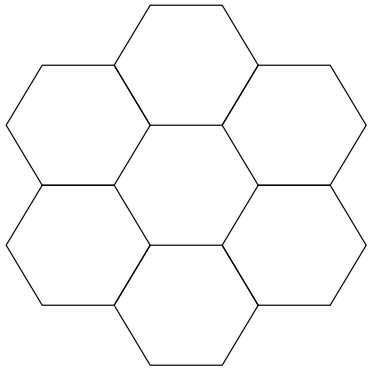

A magic hexagon of order 2 would consist of filling-in the numbers from 1 to 7 in the hexagonal array below. The magic condition means that each of the 9 "lines" of adjacent hexagons would have the same sum. Is this possible?

10. Is there a magic hexagon of order 3?

## 7.3 The pigeonhole principle

### Exercises — 7.3

1. The statement that there are two non-bald New Yorkers with the same number of hairs on their heads requires some careful estimates to justify it. Please justify it.

2. A mathematician, who always rises earlier than her spouse, has developed a scheme – using the pigeonhole principle – to ensure that she always has a matching pair of socks. She keeps only blue socks, green socks and black socks in her sock drawer – 10 of each. So as not to wake her husband she must select some number of socks from her drawer in the early morning dark and take them with her to the adjacent bathroom where she dresses. What number of socks does she choose?

3. If we select 1001 numbers from the set $\{1, 2, 3, \ldots, 2000\}$ it is certain that there will be two numbers selected such that one divides the other. We can prove this fact by noting that every number in the given set can be expressed in the form $2^k \cdot m$ where $m$ is an odd number and using the pigeonhole principle. Write-up this proof.

4. Given any set of 53 integers, show that there are two of them having the property that either their sum or their difference is evenly divisible by 103.

5. Prove that if 10 points are placed inside a square of side length 3, there will be 2 points within $\sqrt{2}$ of one another.

6. Prove that if 10 points are placed inside an equilateral triangle of side length 3, there will be 2 points within 1 of one another.

7. Prove that in a simple graph (an undirected graph with no loops or parallel edges) having $n$ nodes, there must be two nodes having the same degree.

## 7.4 The algebra of combinations

### Exercises — 7.4

1. Use the binomial theorem (with $x = 1000$ and $y = 1$) to calculate $1001^6$.

2. Find $(2x + 3)^5$.

3. Find $(x^2 + y^2)^6$.

4.

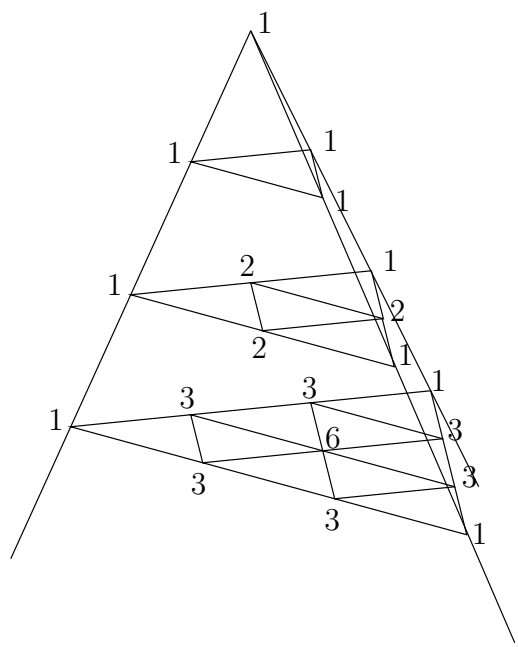

The following diagram contains a 3-dimensional analog of Pascal's triangle that we might call "Pascal's tetrahedron." What would the next layer look like?

5. The student government at Lagrange High consists of 24 members chosen from amongst the general student body of 210. Additionally, there is a steering committee of 5 members chosen from amongst those in student government. Use the multiplication rule to determine two different formulas for the total number of possible governance structures.

6. Prove the identity

$$\binom{n}{k} \cdot \binom{k}{r} \;=\; \binom{n}{r} \cdot \binom{n-r}{k-r}$$

combinatorially.

7. Prove the binomial theorem.

$$\forall n \in \mathbb{N},\ \forall x, y \in \mathbb{R},\ (x+y)^n \;=\; \sum_{k=0}^{n} \binom{n}{k} x^{n-k} y^k$$

# Chapter 8

# Cardinality

## 8.1 Equivalent sets

### Exercises — 8.1

1. Name four sets in the equivalence class of $\{1, 2, 3\}$.

2. Prove that set equivalence is an equivalence relation.

3. Construct a Venn diagram showing the relationships between the sets of sets which are finite, infinite, countable, denumerable and uncountable.

4. Place the sets $\mathbb{N}$, $\mathbb{R}$, $\mathbb{Q}$, $\mathbb{Z}$, $\mathbb{Z} \times \mathbb{Z}$, $\mathbb{C}$, $\mathbb{N}_{2007}$ and $\emptyset$; somewhere on the Venn diagram above. (Note to students (and graders): there are no wrong answers to this question, the point is to see what your intuition about these sets says at this point.)

## 8.2 Examples of set equivalence

### Exercises — 8.2

1. Prove that positive numbers of the form $3k+1$ are equinumerous with positive numbers of the form $4k+2$.

2. Prove that $f(x) = c + \dfrac{(x-a)(d-c)}{(b-a)}$ provides a bijection from the interval $[a, b]$ to the interval $[c, d]$.

3. Prove that any two circles are equinumerous (as sets of points).

4. Determine a formula for the bijection from $(-1, 1)$ to the line $y = 1$ determined by vertical projection onto the upper half of the unit circle, followed by projection from the point $(0, 0)$.

5. It is possible to generalize the argument that shows a line segment is equivalent to a line to higher dimensions. In two dimensions we would show that the unit disk (the interior of the unit circle) is equinumerous with the entire plane $\mathbb{R} \times \mathbb{R}$. In three dimensions we would show that the unit ball (the interior of the unit sphere) is equinumerous with the entire space $\mathbb{R}^3 = \mathbb{R} \times \mathbb{R} \times \mathbb{R}$. Here we would like you to prove the two-dimensional case.

   Gnomonic projection is a style of map rendering in which a portion of a sphere is projected onto a plane that is tangent to the sphere. The sphere's center is used as the point to project from. Combine vertical projection from the unit disk in the x–y plane to the upper half of the unit sphere $x^2 + y^2 + z^2 = 1$, with gnomonic projection from the unit sphere to the plane z = 1, to deduce a bijection between the unit disk and the (infinite) plane.

## 8.3 Cantor's theorem

### Exercises — 8.3

1. Determine a substitution rule – a consistent way of replacing one digit with another along the diagonal so that a diagonalization proof showing that the interval (0, 1) is uncountable will work in decimal. Write up the proof.

2. Can a diagonalization proof showing that the interval (0, 1) is uncountable be made workable in base-3 (ternary) notation?

3. In the proof of Cantor's theorem we construct a set $S$ that cannot be in the image of a presumed bijection from $A$ to $\mathcal{P}(A)$. Suppose $A = \{1, 2, 3\}$ and f determines the following correspondences: $1 \longleftrightarrow \emptyset$, $2 \longleftrightarrow \{1, 3\}$ and $3 \longleftrightarrow \{1, 2, 3\}$. What is $S$?

4. An argument very similar to the one embodied in the proof of Cantor's theorem is found in the Barber's paradox. This paradox was originally introduced in the popular press in order to give laypeople an understanding of Cantor's theorem and Russell's paradox. It sounds somewhat sexist to modern ears. (For example, it is presumed without comment that the Barber is male.)

   > In a small town there is a Barber who shaves those men (and only those men) who do not shave themselves. Who shaves the Barber?

   Explain the similarity to the proof of Cantor's theorem.

5. Cantor's theorem, applied to the set of all sets leads to an interesting paradox. The power set of the set of all sets is a collection of sets, so it must be contained in the set of all sets. Discuss the paradox and determine a way of resolving it.

6. Verify that the final deduction in the proof of Cantor's theorem, "$(y \in S \implies y \notin S) \wedge (y \notin S \implies y \in S)$," is truly a contradiction.

## 8.4 Dominance

### Exercises — 8.4

1. How could the clerk at the Hilbert Hotel accommodate a countable number of new guests?

2. Let $F$ be the collection of all real-valued functions defined on the real line. Find an injection from $\mathbb{R}$ to $F$. Do you think it is possible to find an injection going the other way? In other words, do you think that $F$ and $\mathbb{R}$ are equivalent? Explain.

3. Fill in the details of the proof that dominance is an ordering relation. (You may simply cite the C-B-S theorem in proving anti-symmetry.)

4. We can inject $\mathbb{Q}$ into $\mathbb{Z}$ by sending $\pm\frac{a}{b}$ to $\pm 2^a 3^b$. Use this and another obvious injection to (in light of the C-B-S theorem) reaffirm the equivalence of these sets.

## 8.5 The continuum hypothesis and the generalized continuum hypothesis

No Exercises in this section.

# Chapter 9

# Proof techniques IV — Magic

## 9.1 Morley's miracle

### Exercises — 9.1

1.

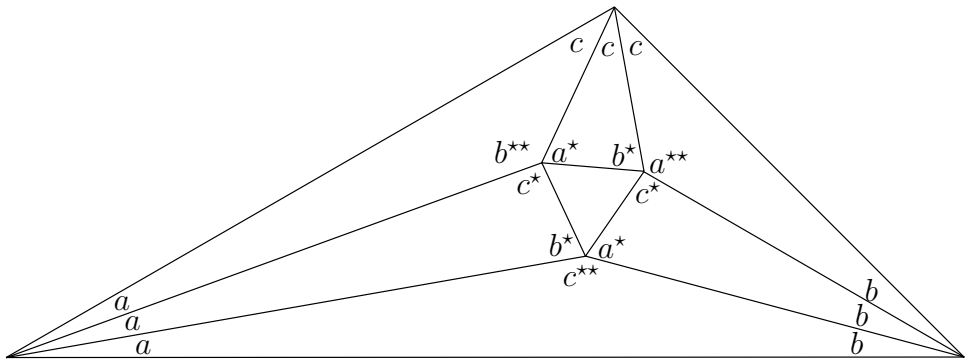

What value should we get if we sum all of the angles that appear around one of the interior vertices in the finished diagram? Verify that all three have the correct sum.

2. In this section we talked about similarity. Two figures in the plane are similar if it is possible to turn one into the other by a sequence of mappings: a translation, a rotation and a scaling.

Geometric similarity is an equivalence relation. To fix our notation, let $T(x, y)$ represent a generic translation, $R(x, y)$ a rotation and $S(x, y)$ a scaling – thus a generic similarity is a function from $\mathbb{R}^2$ to $\mathbb{R}^2$ that can be written in the form $S(R(T(x, y)))$.

Discuss the three properties of an equivalence relation (reflexivity, symmetry and transitivity) in terms of geometric similarity.

## 9.2 Five steps into the void

### Exercises — 9.2

1. Do the algebra (and show all your work!) to prove that invariant defined in this section actually has the value 1 for the set of all the men occupying the $x$-axis and the lower half-plane.

2. "Escape of the clones" is a nice puzzle, originally proposed by Maxim Kontsevich. The game is played on an infinite checkerboard restricted to the first quadrant – that is the squares may be identified with points having integer coordinates $(x, y)$ with $x > 0$ and $y > 0$. The "clones" are markers (checkers, coins, small rocks, whatever...) that can move in only one fashion – if the squares immediately above and to the right of a clone are empty, then it can make a "clone move." The clone moves one space up and a copy is placed in the cell one to the right. We begin with three clones occupying cells $(1, 1), (2, 1)$ and $(1, 2)$ – we'll refer to those three checkerboard squares as "the prison." The question is this: can these three clones escape the prison?

   You must either demonstrate a sequence of moves that frees all three clones or provide an argument that the task is impossible.

## 9.3 Monge's circle theorem

### Exercises — 9.3

1. There is a scenario where the proof we have sketched for Monge's circle theorem doesn't really work. Can you envision it? Hint: consider two relatively large spheres and one that is quite small.